Year 2 Maths Homework

Use counters to make doubles.

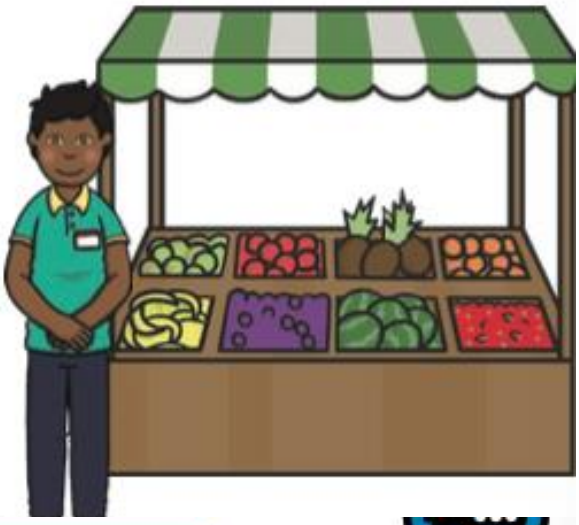

Double 4 is

5 + 5 =

Double 6 is

What is next?

Circle the matching calculation.

8 + 8 =

Double 9 is

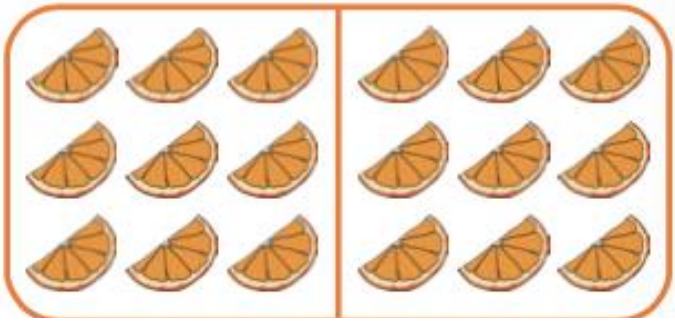

Finish the doubles.

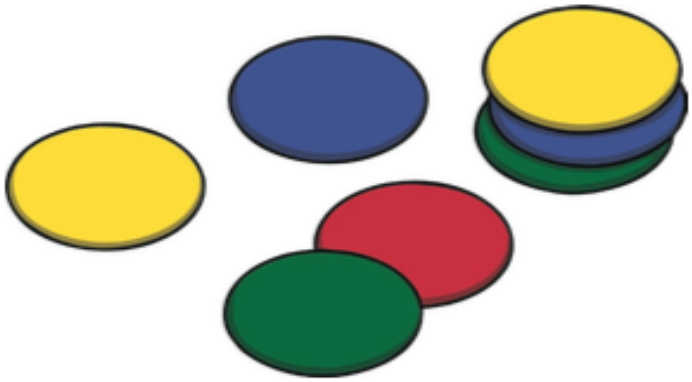

1 → 2

2 →

3 →

4 →

5 →

What is the pattern?

How many more can you find?

4.

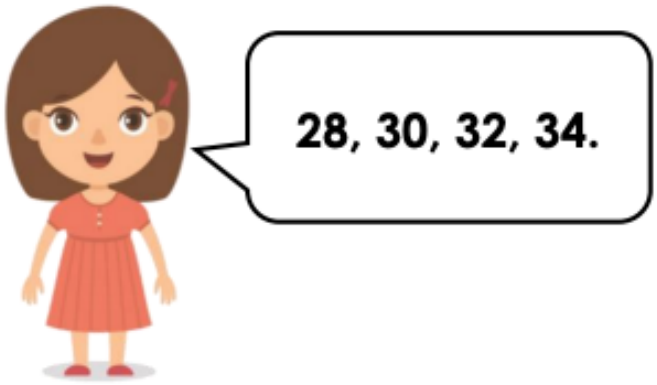

Emma is counting in 2s.

1	2	3	4	5	6	7	8	9	10
11	12	13	14	15	16	17	18	19	20
21	22	23	24	25	26	27	28	29	30
31	32	33	34	35	36	37	38	39	40
41	42	43	44	45	46	47	48	49	50

What will two more than 34 be?

VF
HW/Ex

5.

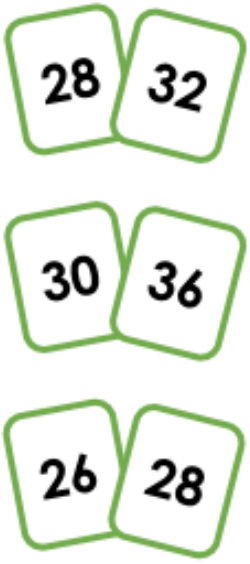

Match the digit cards to the correct sequence.

A. 22, 24, ___, ___, 30

B. 34, ___, 30, ___, 26

C. 28, ___, 32, 34, ___

VF
HW/Ex

6.

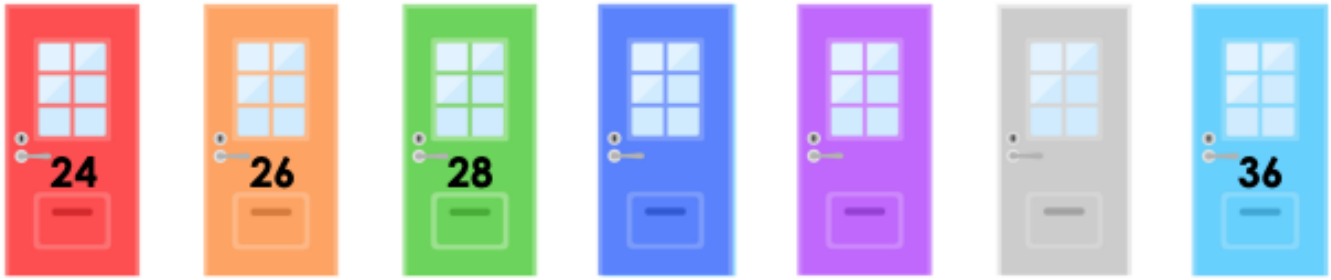

Postman Paul is delivering letters. He only delivers to house numbers that he says when counting in 2s.

Will he deliver a letter to house number 35? Explain how you know.