Year 1 Homework

Making Doubles

1.

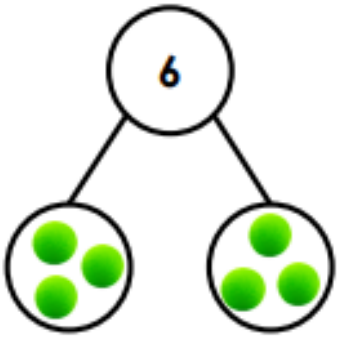

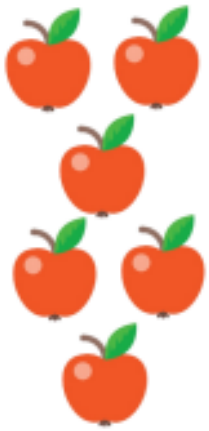

Circle the odd one out.

3 + 3 = 9

VF
HW/Ext

2. Complete the part whole models below.

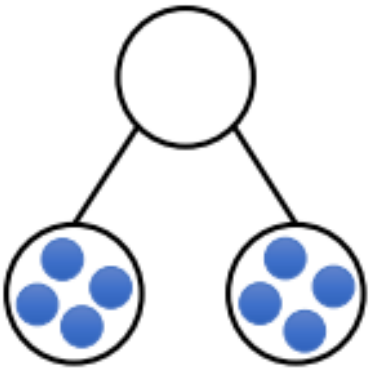

A

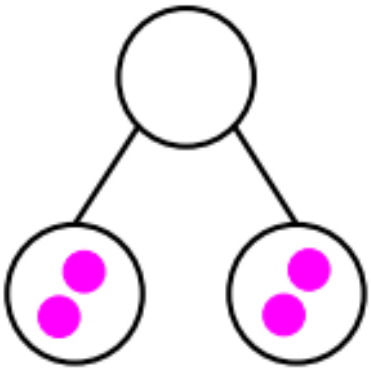

B

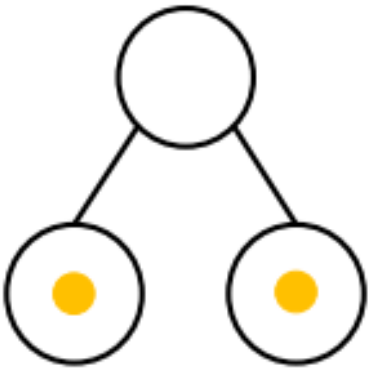

C

VF
HW/Ext

3.

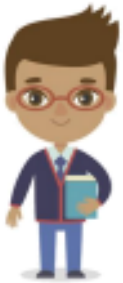

Joe thinks that all of the calculations below are correct.

Double 4 is 8

Double 5 is 8

Double 3 is 6

Is he right? Explain why.

RPS
HW/Ext

Making Doubles

4.

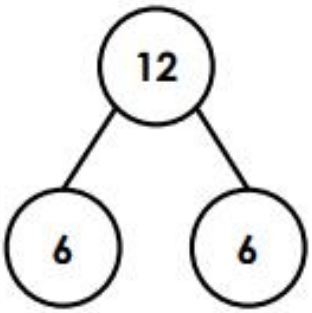

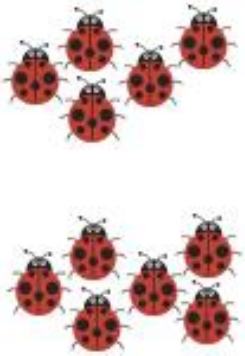

Circle the odd one out.

6 + 6 = 12

VF
HW/Ext

5. Complete the part whole models below.

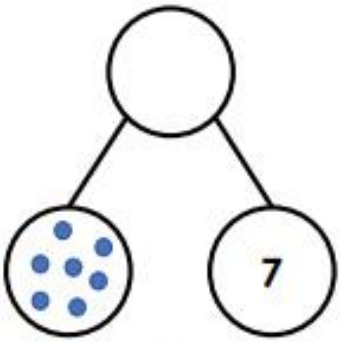

A

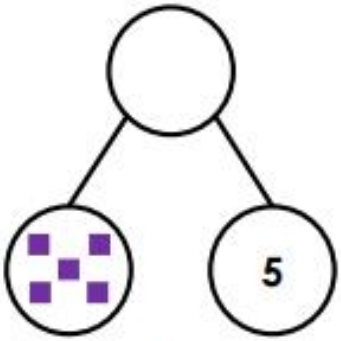

B

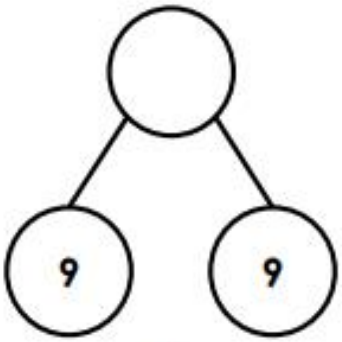

C

VF
HW/Ext

6.

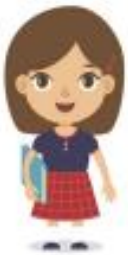

Tia thinks that all of the calculations below are correct.

Double 10 is 20

Double 6 is 14

Double 8 is 16

Is she right? Explain why.

RPS
HW/Ext