Year 1 Maths Homework

Find and Make Number Bonds

1. Match the related number bonds to find the odd one out.

A.

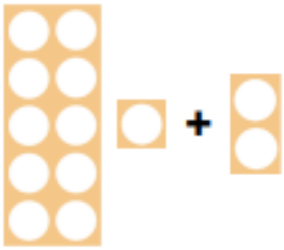

B.

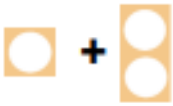

C.

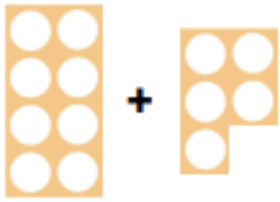

VF
HW/Ext

2. Match the representations to a related number bond.

A.

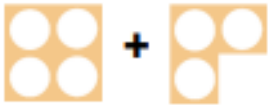

B.

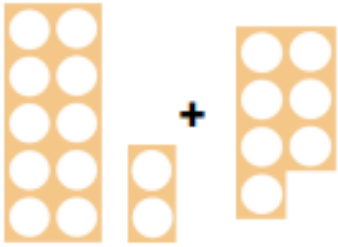

C.

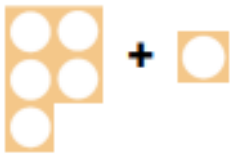

14 + 3

15 + 1

12 + 6

2 + 7

VF
HW/Ext

3.

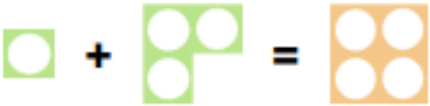

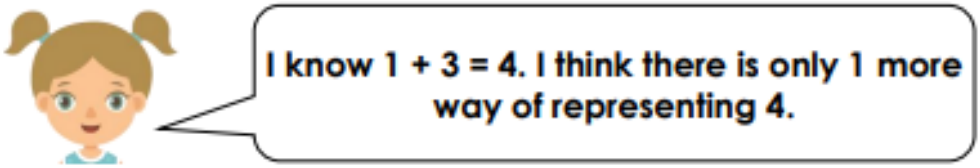

Emma says,

Is she correct? Prove it.

RPS
HW/Ext

Find and Make Number Bonds

4. Match the related number bonds to find the odd one out.

A.

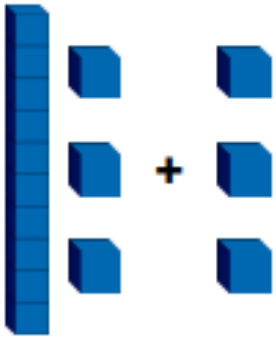

B.

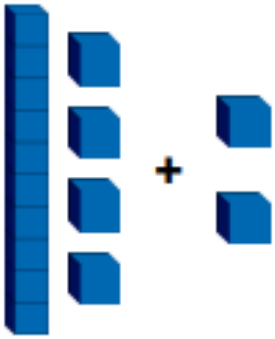

C.

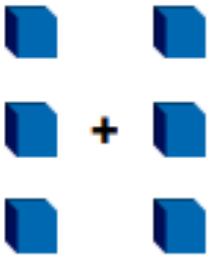

VF
HW/Ext

5. Match the representations to a related number bond.

A.

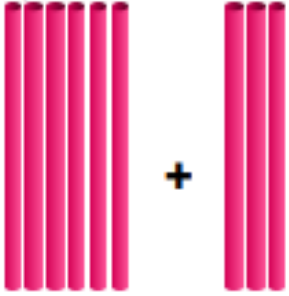

B.

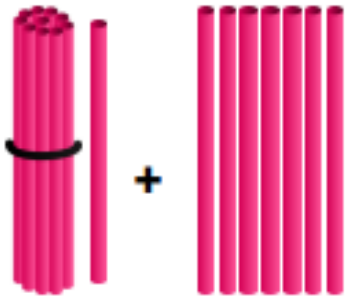

C.

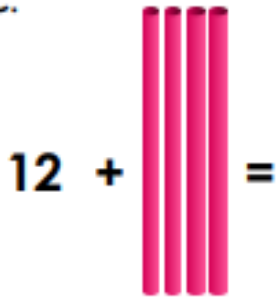

2 + 4	1 + 7	13 + 6	6 + 2

VF
HW/Ext

6.

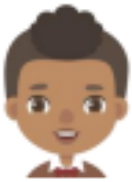

Jack says,

I know 11 + 4 = 15. I think there are 4 more ways of representing 15.

Is he correct? Prove it.

RPS
HW/Ext