Year 1 Maths Work

One More One Less

4. Find one less than each of the numbers shown below.

A.

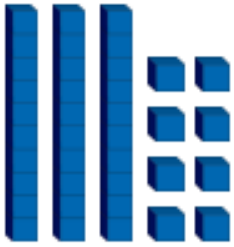

B.

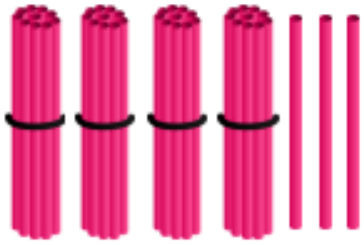

C.

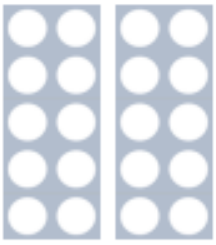

VF
HW/Ext

5. Match each representation to the numbers that are one more and one less.

One less		One more
32	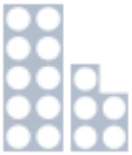	34
14	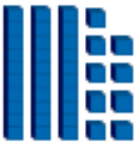	40
38	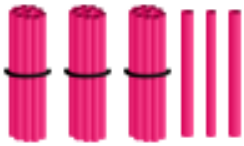	16

VF
HW/Ext

6.

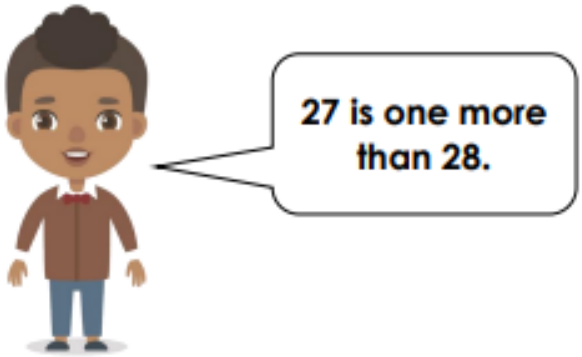

Ant is finding one more than a number.

1	2	3	4	5	6	7	8	9	10
11	12	13	14	15	16	17	18	19	20
21	22	23	24	25	26	27	28	29	30
31	32	33	34	35	36	37	38	39	40
41	42	43	44	45	46	47	48	49	50

Is he correct? Explain your answer.

RPS
HW/Ext

One More One Less

4. Find one less than each of the numbers shown below.

A.

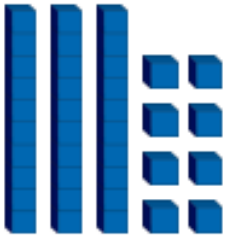

B.

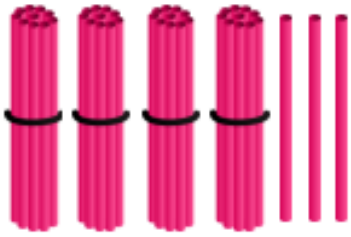

C.

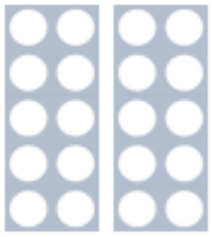

VF
HW/Ext

5. Match each representation to the numbers that are one more and one less.

One less		One more
32	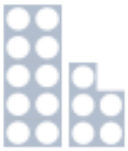	34
14	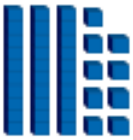	40
38	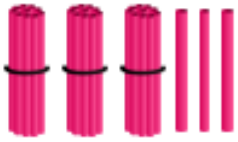	16

VF
HW/Ext

6.

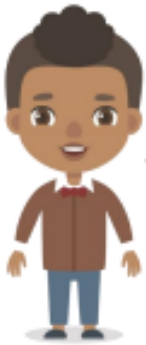

Ant is finding one more than a number.

27 is one more than 28.

1	2	3	4	5	6	7	8	9	10
11	12	13	14	15	16	17	18	19	20
21	22	23	24	25	26	27	28	29	30
31	32	33	34	35	36	37	38	39	40
41	42	43	44	45	46	47	48	49	50

Is he correct? Explain your answer.

RPS
HW/Ext