18/10/23

Year 2 Maths Homework

Year 2

Please complete the following sheet.

Add across a 10

1

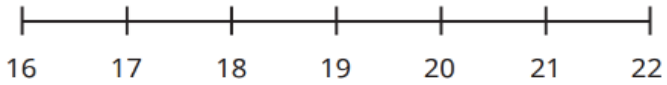

a) Use the number line to work out the additions.

16 + 1 16 + 3 16 + 5
16 + 2 16 + 4 16 + 6

b) Work out 16 + 7

Talk to a partner about how you did it.

2 Use number bonds to complete the additions.
The first one has been done for you.

a)

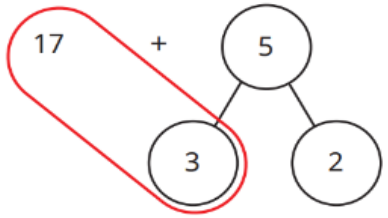

20 + 2 = 22

b)

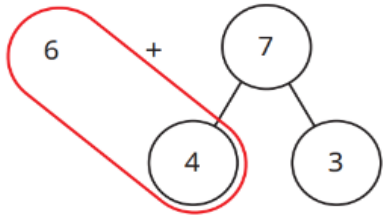

10 + 3 = ☐

c)

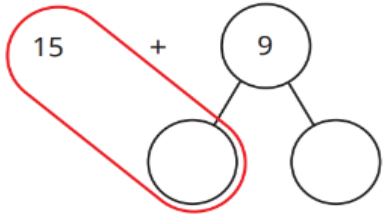

☐ + ☐ = ☐

3 Work out the additions.

a) 14 + 9
b) 18 + 4
c) 19 + 6
d) 7 + 15
e) 4 + 19
f) 18 + 3

4

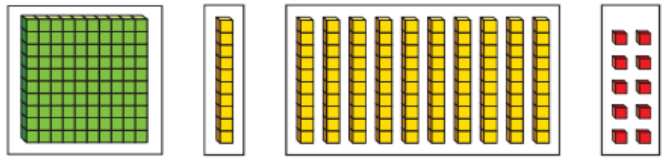

Which two pictures show 10?

What is the same about the two pictures?
What is different?

Add across a 10

c) 15 + 9

☐ + ☐ = ☐

3 Work out the additions.

a) 14 + 9
b) 18 + 4
c) 19 + 6
d) 7 + 15
e) 4 + 19
f) 18 + 3

4

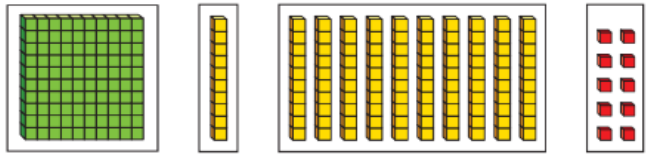

Which two pictures show 10?

What is the same about the two pictures?
What is different?

5 Work out the additions.

a)

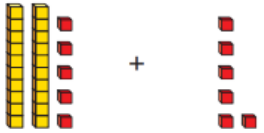

b)

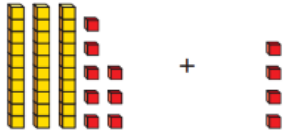

c)

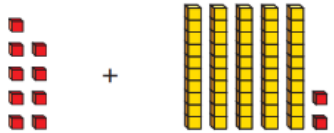

d)

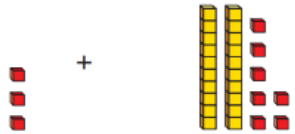

6 Work out the additions

a) 25 + 6
b) 38 + 4
c) 9 + 52
d) 3 + 27
e) 74 + 9
f) 64 + 9
g) 54 + 8
h) 4 + 58