Count in 50s

1 How many cards does each person have?

Filip	Eva	Mo	Aisha
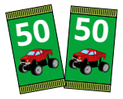	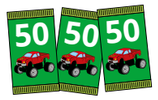	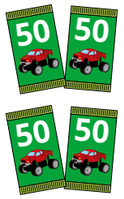	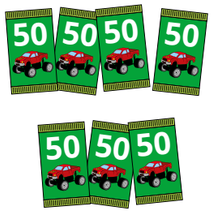

Teddy has 8 packs of cards.

How many cards does Teddy have?

Teddy has _____ cards.

2 Complete the number tracks.

200	250	300					550

650		750	800				

	600	550		450			300

3

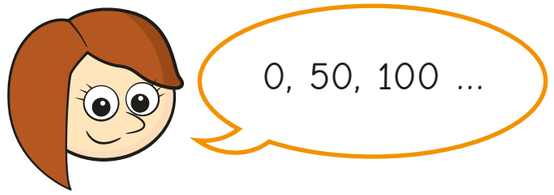

Rosie is counting up in 50s from 0 to 1,000

Circle all the numbers that Rosie will say.

505 **750** **75** **350** **240** **800** **950**

4

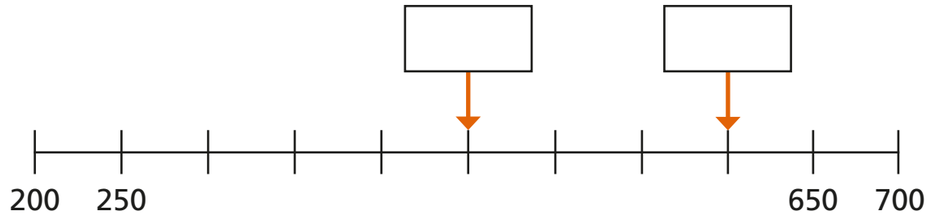

What numbers are the arrows pointing to?

5

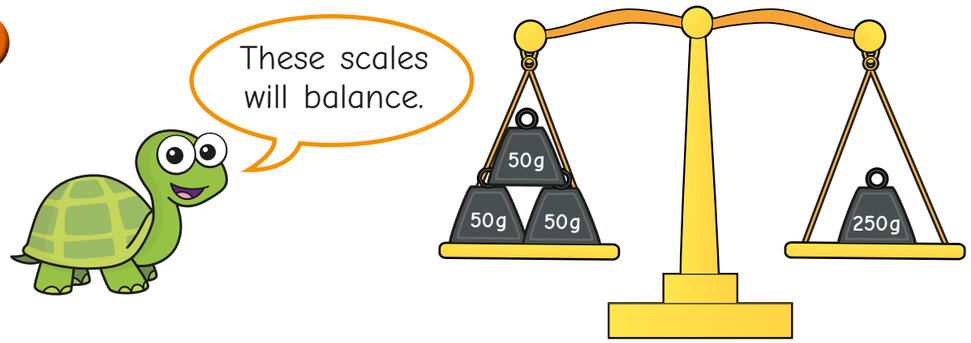

Is Tiny correct? _____

How do you know?

© White Rose Maths 2022

6 Whitney and Dexter are playing darts.

a)

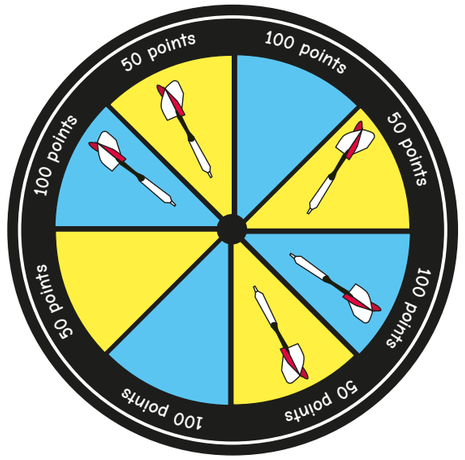

Whitney throws 5 darts.

How many points has Whitney scored?

How did you work this out? Talk about it with a partner.

b) Dexter scores 450 points with 5 darts.

Where could his darts have landed?

Draw your answer on the dartboard.

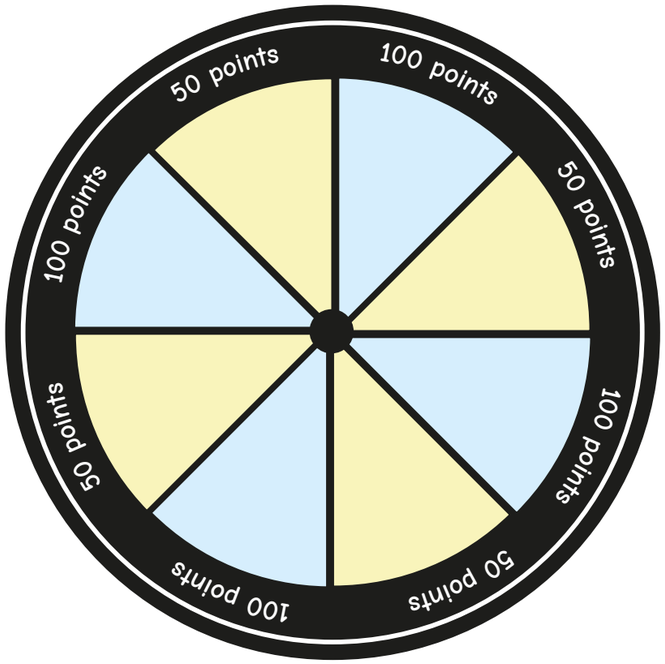

c)

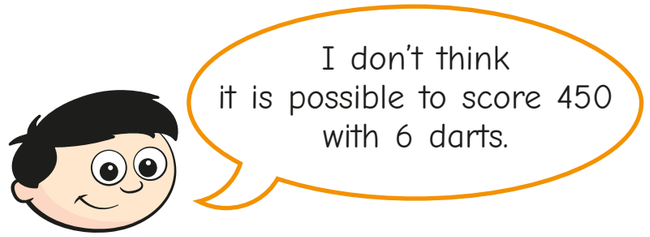

Is Dexter correct? _____

Explain how you know.

_____

_____

_____

_____

7

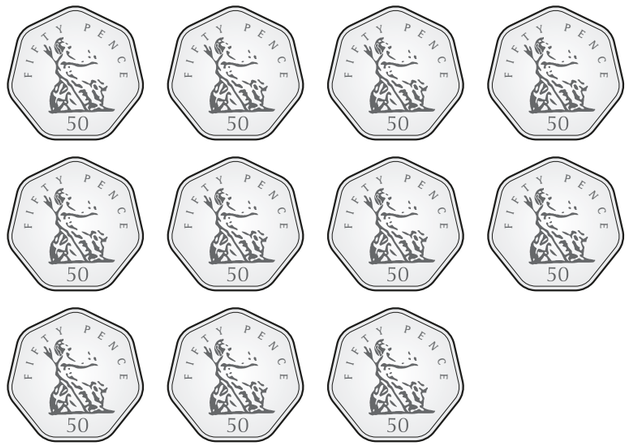

How much money is there?

© White Rose Maths 2022