27/09/23

Year 2 Maths Homework

Year 2

Complete the number tracks.

	5	10	15						
				35	30				
	50					75			

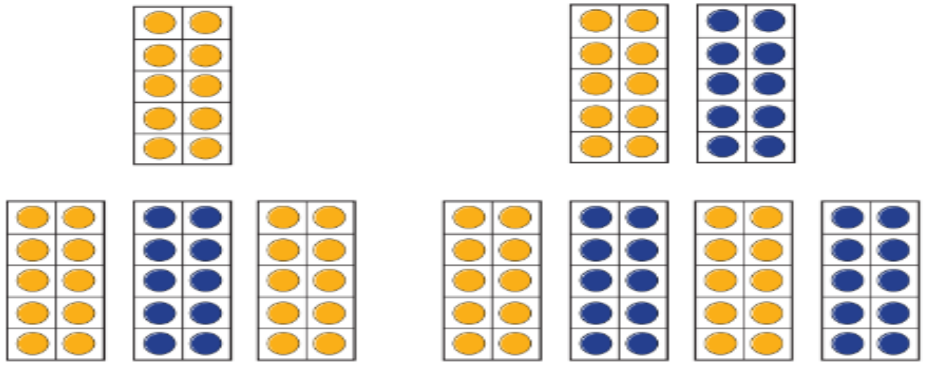

What numbers are shown?

What do you notice?

Complete the number tracks.

0	10								
					40	30			

1

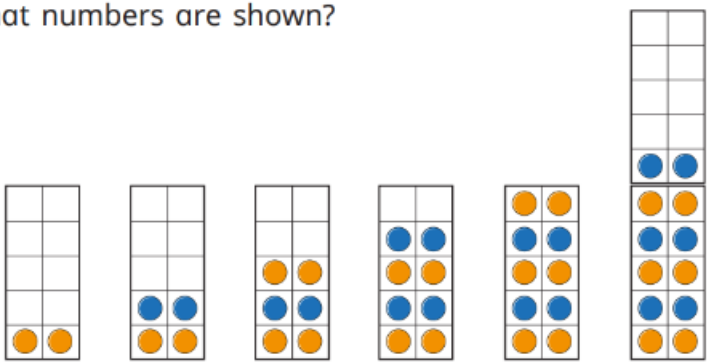

What numbers are shown?

2 Complete the number tracks.

0	2			8	10	12			

22	20					10			

3

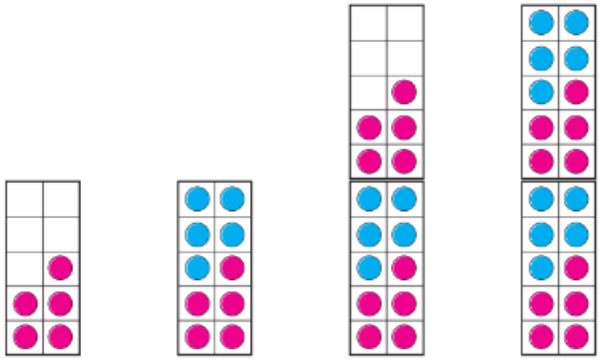

What numbers are shown?

What do you notice?

4 Complete the number tracks.

	5	10	15						

				35	30				

	50					75			

5

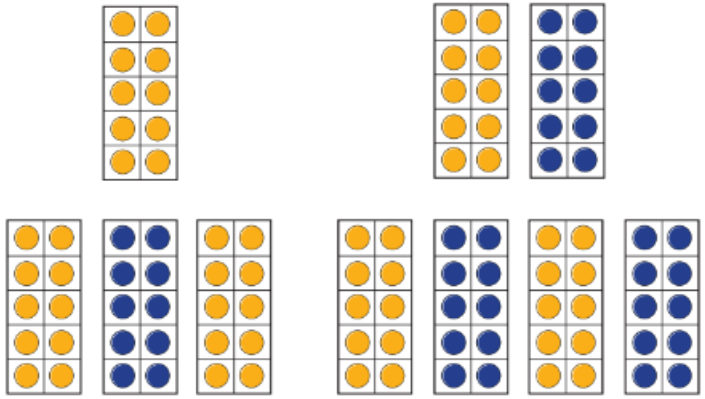

What numbers are shown?

What do you notice?

6 Complete the number tracks.

0	10								

					40	30			