20/06/23

Year 5/6 Maths Homework

Year 5

Question 1: Work out each of the following divisions

(a) 30 ÷ 10 (b) 90 ÷ 10 (c) 120 ÷ 10 (d) 250 ÷ 10

(e) 800 ÷ 10 (f) 380 ÷ 10 (g) 4000 ÷ 10 (h) 1600 ÷ 10

(i) 9 ÷ 10 (j) 2 ÷ 10 (k) 1 ÷ 10 (l) 7 ÷ 10

Question 2: Work out each of the following divisions

(a) 200 ÷ 100 (b) 500 ÷ 100 (c) 900 ÷ 100 (d) 1400 ÷ 100

(e) 4800 ÷ 100 (f) 6200 ÷ 100 (g) 3000 ÷ 100 (h) 1000 ÷ 100

(i) 17000 ÷ 100 (j) 53000 ÷ 100 (k) 2810 ÷ 100 (l) 9145 ÷ 100

Question 3: Work out each of the following divisions

(a) 4000 ÷ 1000 (b) 7000 ÷ 1000 (c) 16000 ÷ 1000 (d) 86000 ÷ 1000

(e) 50000 ÷ 1000 (f) 370000 ÷ 1000 (g) 1900 ÷ 1000 (h) 4250 ÷ 1000

Year 6

Coordinates: Reflecting Shapes in the First Quadrant

Draw the new shapes once it has been reflected over the mirror line on each grid below. Write the new coordinates of the highlighted corner on each shape.

1)

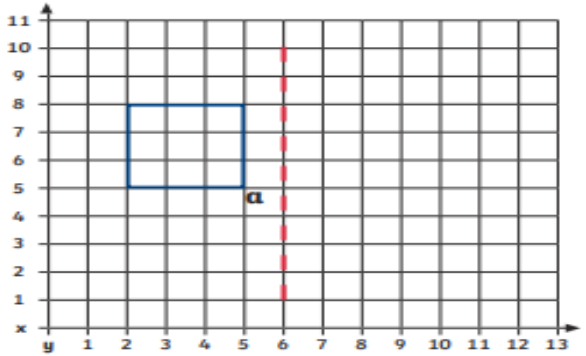

New coordinates of corner a = _____

2)

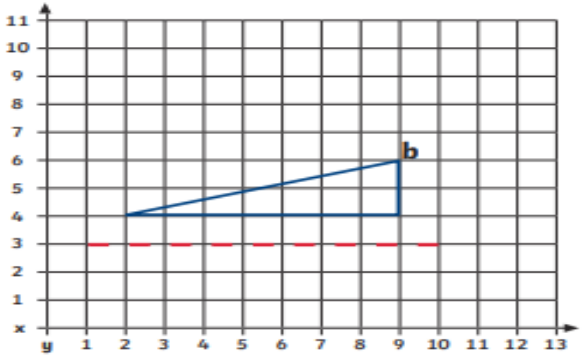

New coordinates of corner b = _____

3)

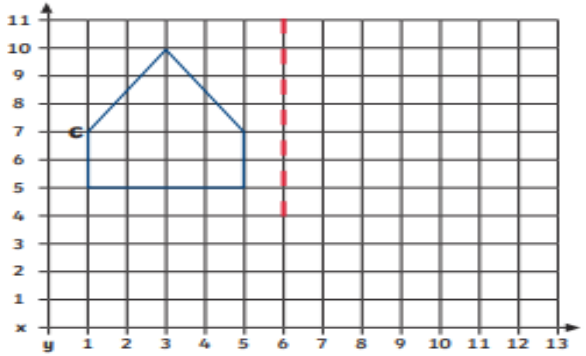

New coordinates of corner c = _____

4)

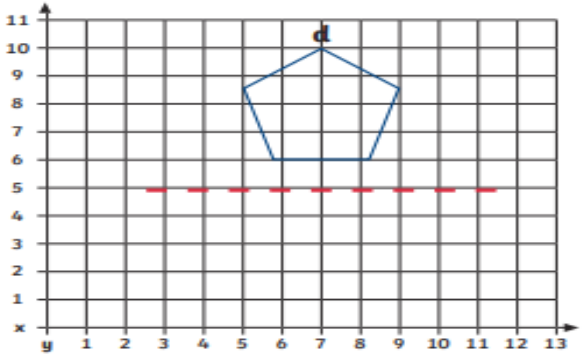

New coordinates of corner d = _____

5)

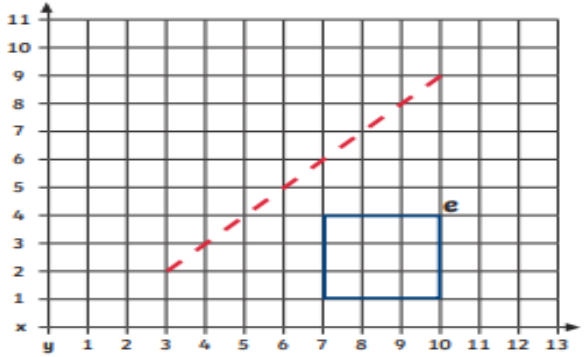

New coordinates of corner e = _____

6)

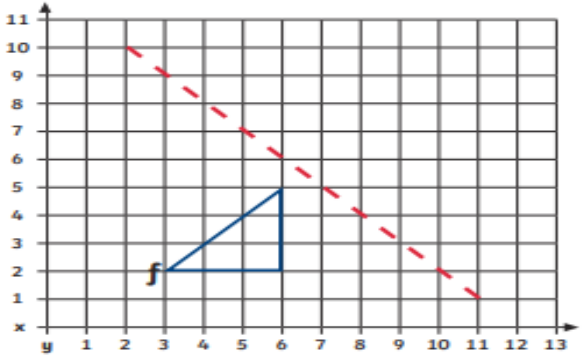

New coordinates of corner f = _____