Hundredths as decimals

1 Complete the table.

Hundred square	Words	Fraction	Decimal
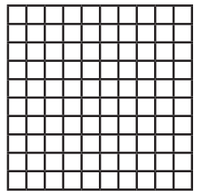	thirty-six hundredths		
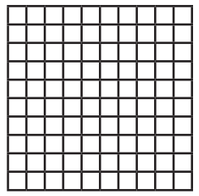		$\frac{82}{100}$	
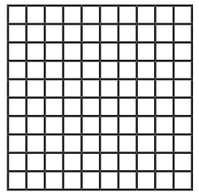			0.27
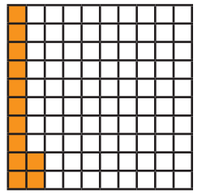			
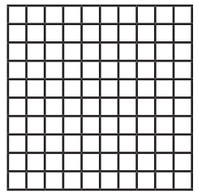	seven tenths		
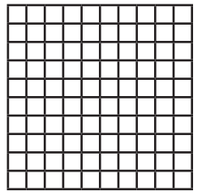			0.3

2 Draw decimal place value counters to represent the numbers.

a) 0.03

c) 0.53

b) 0.5

d) 0.35

3 The counters represent tenths and hundredths.

a)

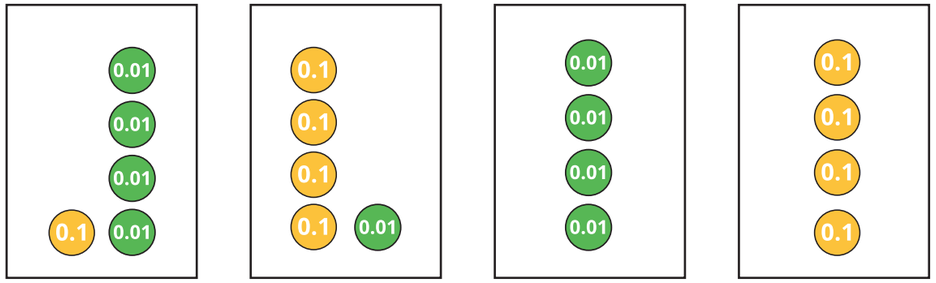

Match the decimals to the groups of counters.

0.04 | 0.4 | 0.14 | 0.41

b) Write each decimal as a fraction.

0.04 = ☐ 0.4 = ☐ 0.14 = ☐ 0.41 = ☐

© White Rose Maths 2022

4

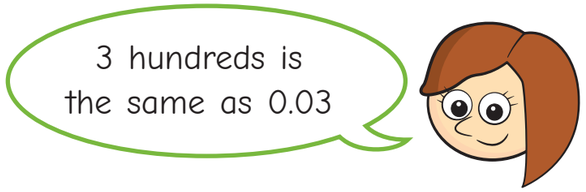

Is Rosie correct? _____

Explain your answer.

_____

_____

5 Match the decimals to the descriptions.

Some of the numbers can be described in two ways.

1.3	one tenth and three hundredths
	thirty hundredths
0.03	one and three tenths
	thirteen tenths
0.3	thirteen hundredths
	three tenths
0.13	three hundredths

6

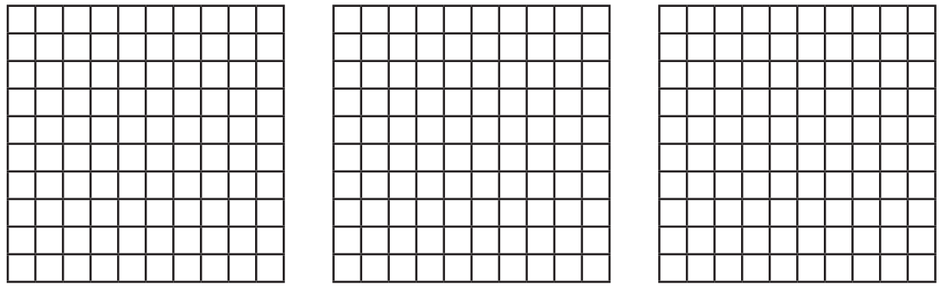

Shade the hundred squares to represent 0.12 in three different ways.

Compare answers with a partner.

What is the same? What is different?

7

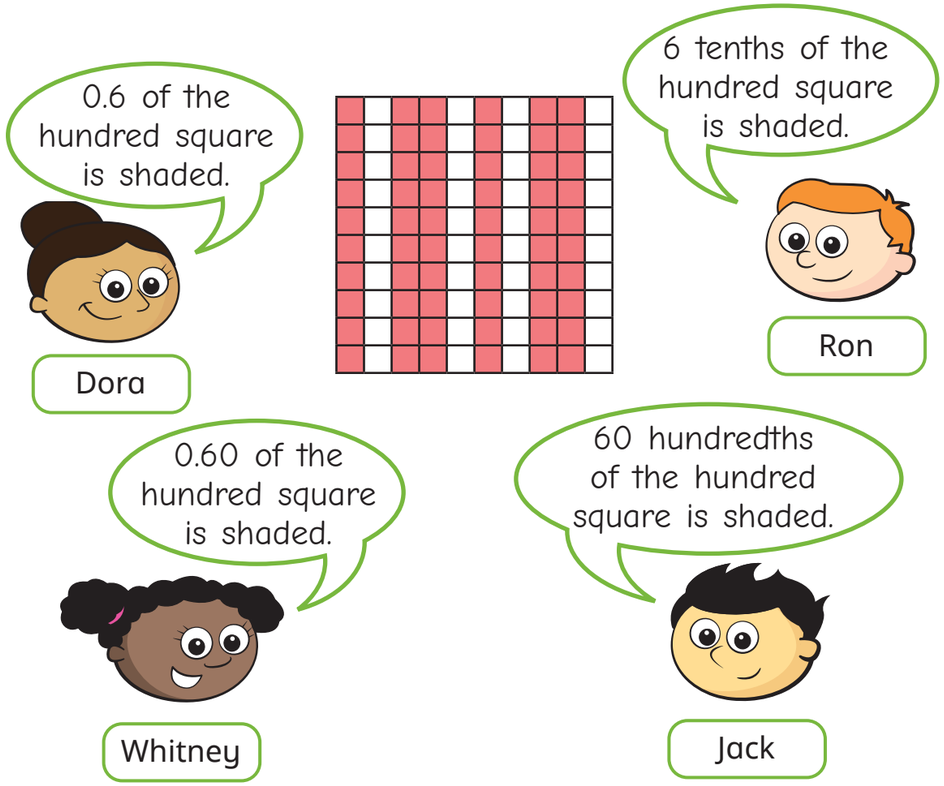

Who do you agree with? _____

Explain why.

© White Rose Maths 2022