Add and subtract capacity and volume

1

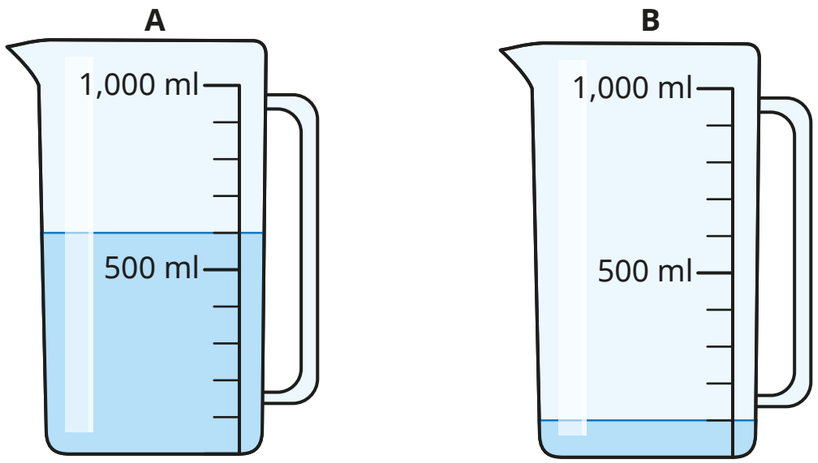

Brett has some measuring jugs.

a) How much water is in jug A? ☐ ml

b) How much water is in jug B? ☐ ml

c) Brett pours the water from jugs A and B into jug C.

What is the total amount of water in jug C? ☐ ml

2

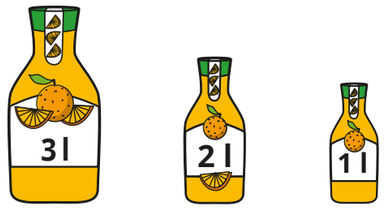

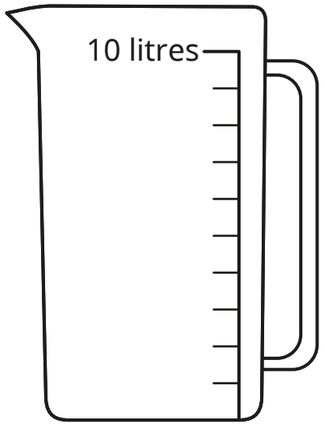

Kim has some bottles of juice.

a) How much juice does she have altogether? ☐ l

b) She pours all the juice into a jug.

Draw a line on the jug to show how much juice there is.

3

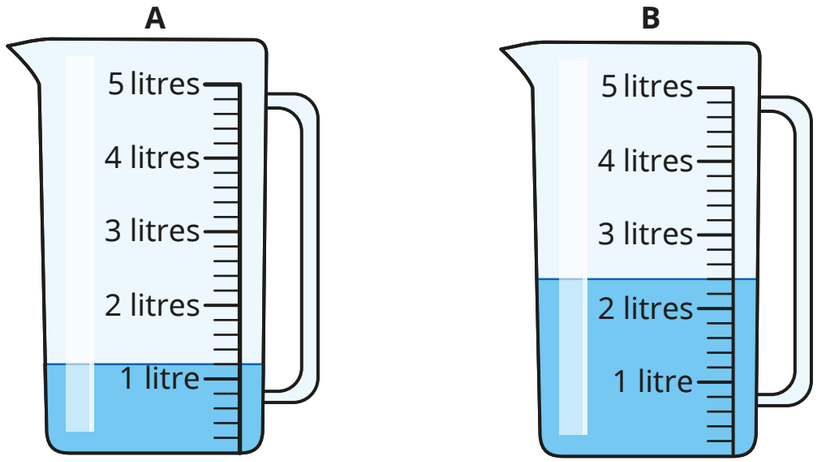

Mo has two jugs of water.

How much water does Mo have in total?

☐ l ☐ ml

4

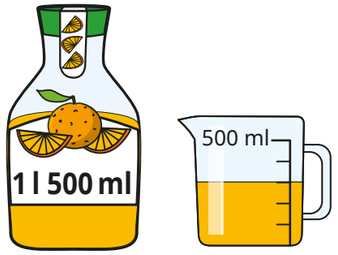

Dani has 1 litre 500 ml of juice in a bottle.

She pours some of the juice into a jug.

How much juice is in the **bottle** now? ☐ l ☐ ml

5 A fish tank has 3 litres 700 ml of water in it.

The capacity of the fish tank is 4 litres 900 ml.

How much more water can fit in the fish tank?

☐ l ☐ ml

© White Rose Maths 2022

6

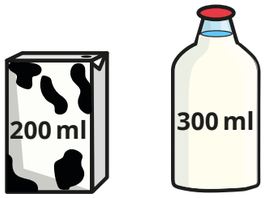

A carton can hold 200 ml of milk.

A bottle can hold 300 ml of milk.

a)

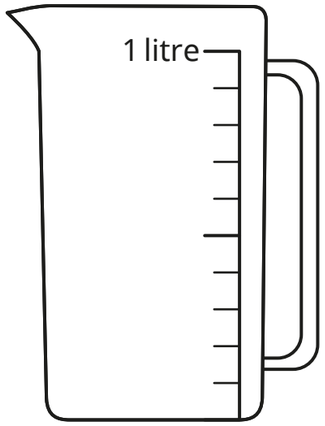

Three milk cartons are emptied into a jug.

Draw a line on the jug to show how much milk there is.

b) How many bottles can be filled by the milk in the jug?

☐ bottles

7 Complete the number sentences.

a) 1 l 400 ml + 3 l 150 ml = ☐ l ☐ ml

b) 7 l 950 ml + 2 l 10 ml = ☐ l ☐ ml

c) 25 l 350 ml – 11 l 200 ml = ☐ l ☐ ml

d) 50 l 729 ml – 20 l 728 ml = ☐ l ☐ ml

e) 1 l – ☐ ml = 300 ml

8

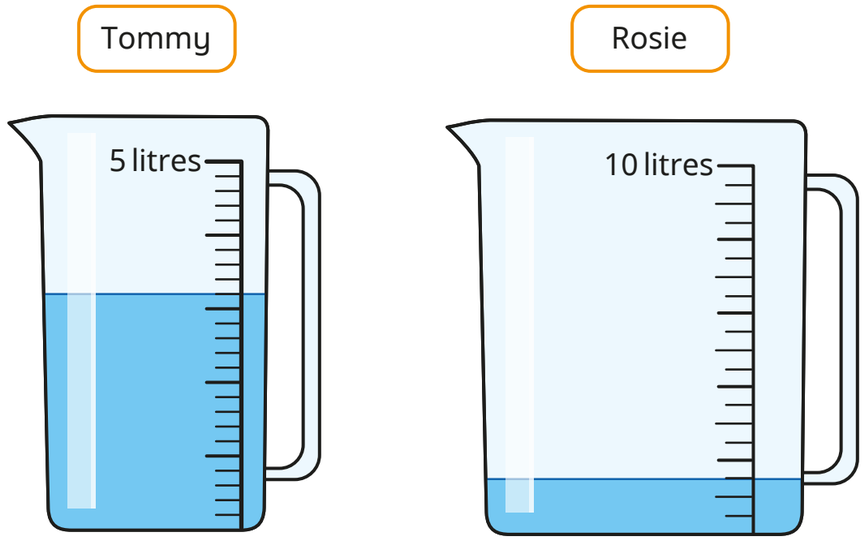

Tommy and Rosie each have a measuring jug with some water inside.

They want to put all their water into one jug.

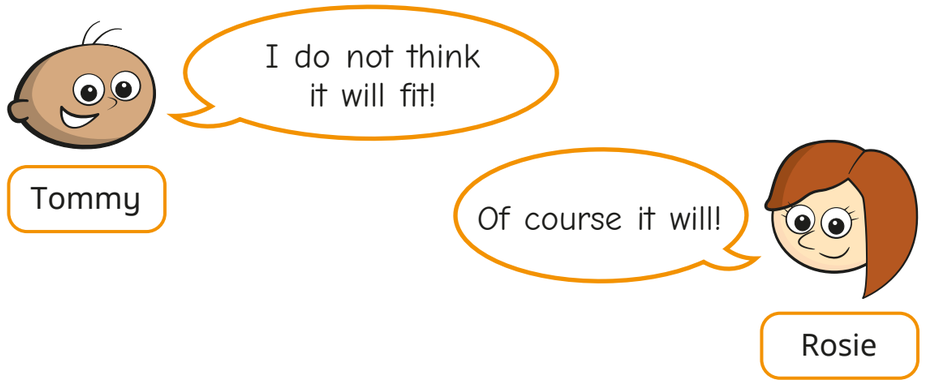

Rosie decides to pour her water into Tommy's jug.

Who is correct? _____

Talk about it with a partner.

© White Rose Maths 2022