Year 2 – Maths Homework

To help you understand what we have been learning this week I would like you to complete the following questions into your homework book.

I would also like you to spend some time reading with an adult at home and to write this down in the reading record tracking sheet in the front of your homework book.

Remember homework is due in on **WEDNESDAY 1st MARCH.**

Answer the following questions in your homework book.

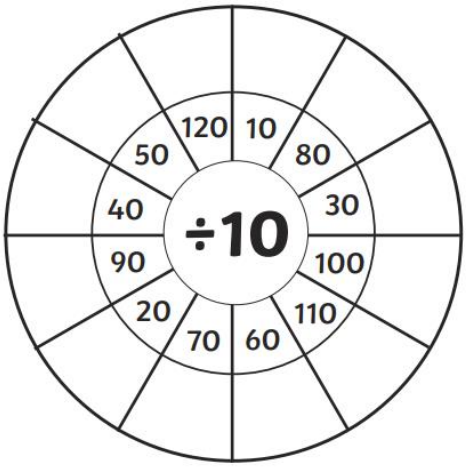

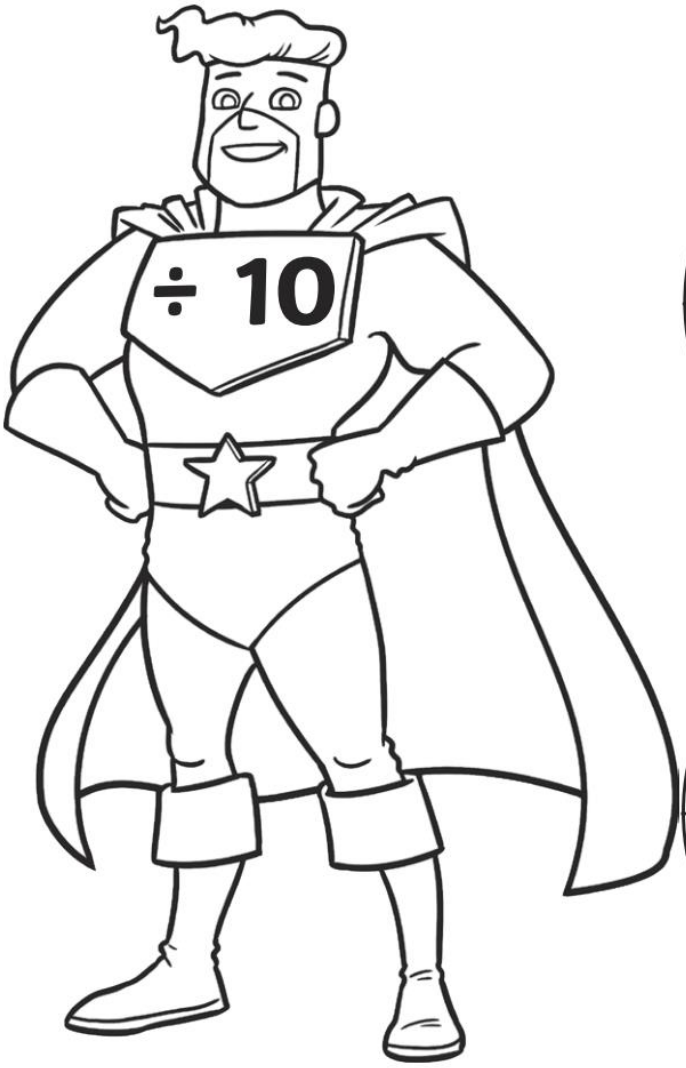

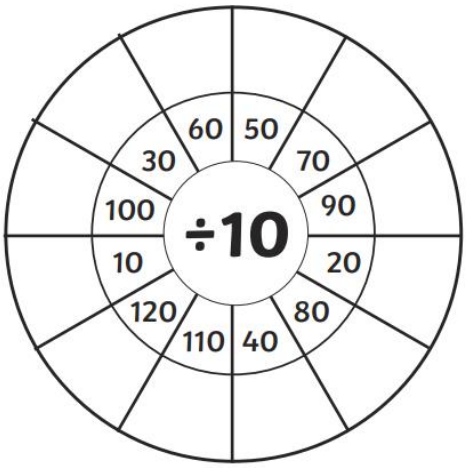

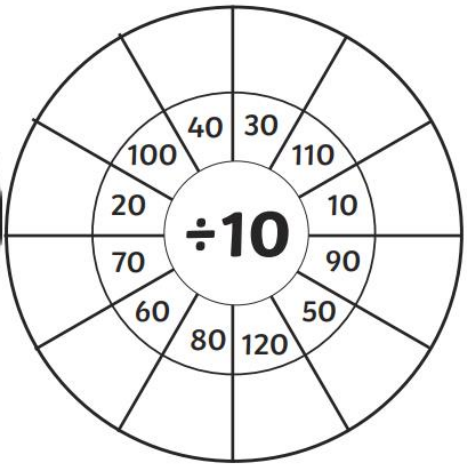

Fill in the division wheels using your knowledge of dividing by 10:

Dividing by 10 Space Race

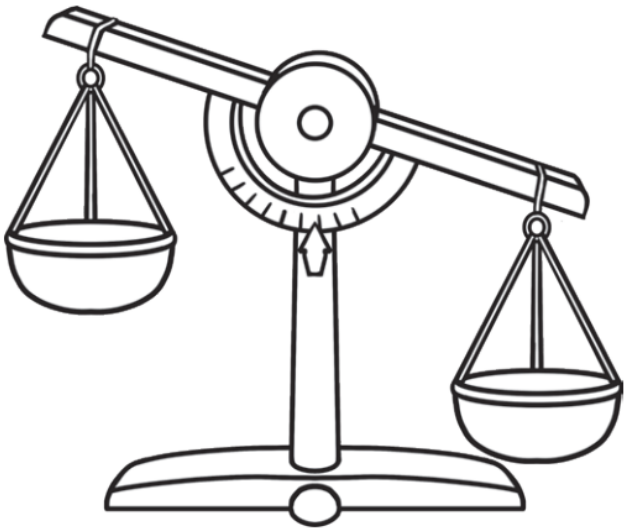

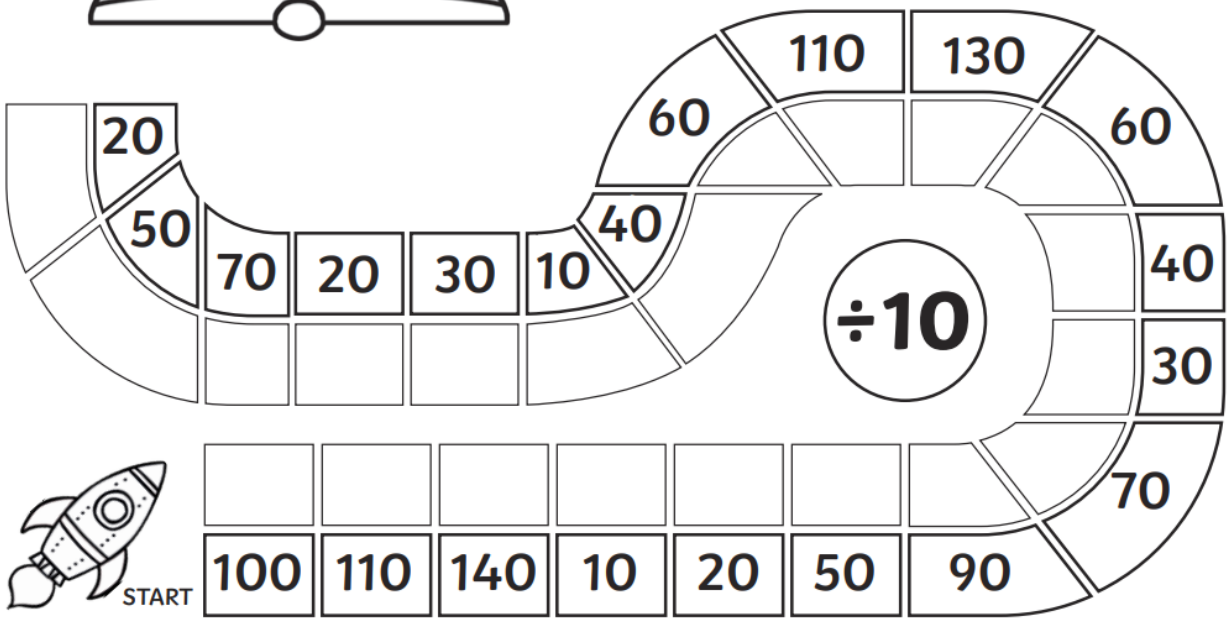

Divide the numbers on the track by 10 and write your answers as you go. Use a timer to see how long it takes you to finish the race!

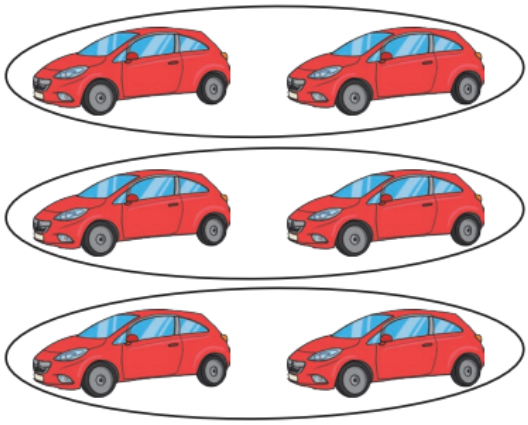

Arrays are pictures that help us see numbers in rows and columns. Write the rows and columns, the repeated addition and a multiplication number sentences for each array.

3 rows of 2 cars.

2 + 2 + 2 = _____ cars.

3 x 2 = _____ cars.

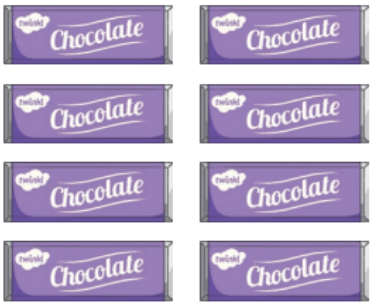

_____ rows of _____ chocolates.

_____ + _____ + _____ + _____ =

_____chocolates.

_____ x _____ = _____ chocolates.

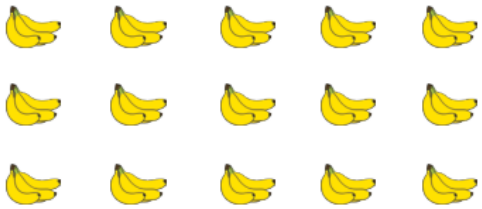

_____ rows of _____ bananas.

_____ + _____ + _____ = _____ bananas.

_____ x _____ = _____ bananas.