Half Term Maths Homework KS1 – Year 2

You can answer the following questions in your homework book!

5 Times Table

Questions:

a. 2 × 5 = _____

b. 3 × 5 = _____

c. 4 × 5 = _____

d. 5 × 5 = _____

e. 6 × 5 = _____

f. 7 x 5 = _____

Count in 5s and colour in the grid:

1	2	3	4	5	6	7	8	9	10
11	12	13	14	15	16	17	18	19	20
21	22	23	24	25	26	27	28	29	30
31	32	33	34	35	36	37	38	39	40
41	42	43	44	45	46	47	48	49	50
51	52	53	54	55	56	57	58	59	60
61	62	63	64	65	66	67	68	69	70
71	72	73	74	75	76	77	78	79	80
81	82	83	84	85	86	87	88	89	90
91	92	93	94	95	96	97	98	99	100

How many of each?

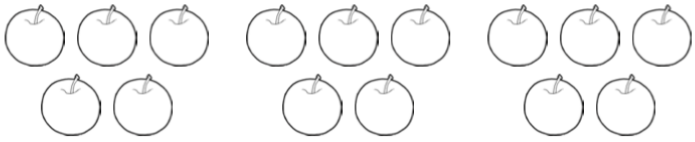

_____ × _____ = _____

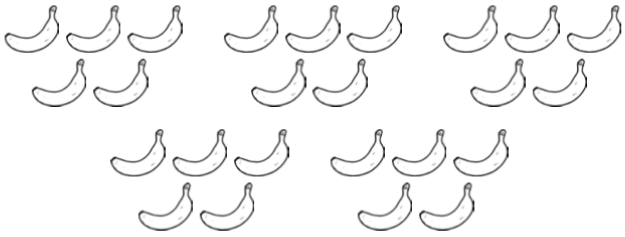

_____ × _____ = _____

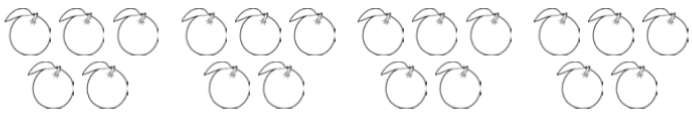

_____ × _____ = _____

Recognise Equal Groups

1a.

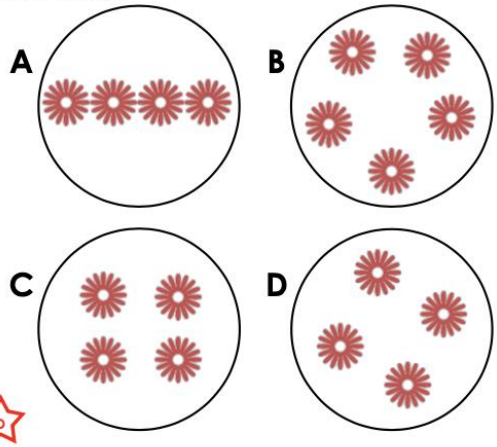

Which groups are equal? Explain your reasoning.

D

R

2a.

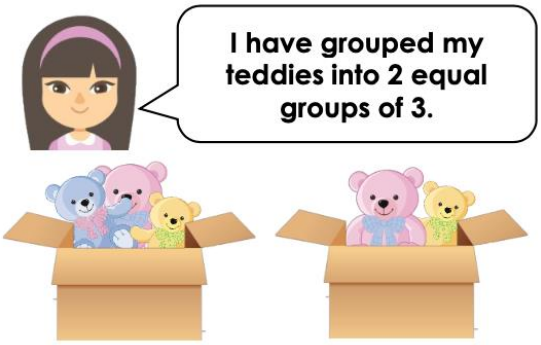

Olivia says,

What mistake has she made? Explain your answer.

D

R

3a.

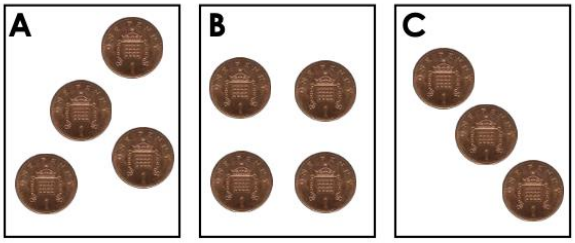

Justin is counting his pocket money.

He is making equal groups that each have the same amount of money.

Which group is not equal to the others?

D

PS

Recognise Equal Groups

1b.

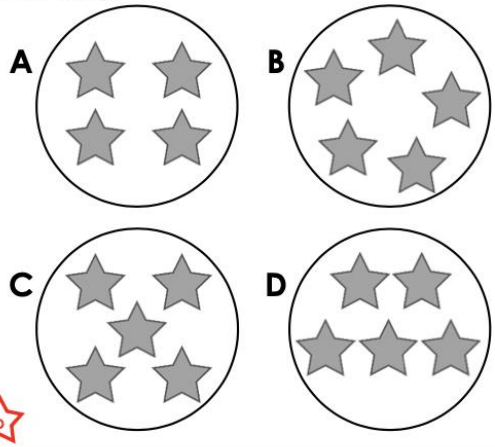

Which groups are equal? Explain your reasoning.

D

R

2b.

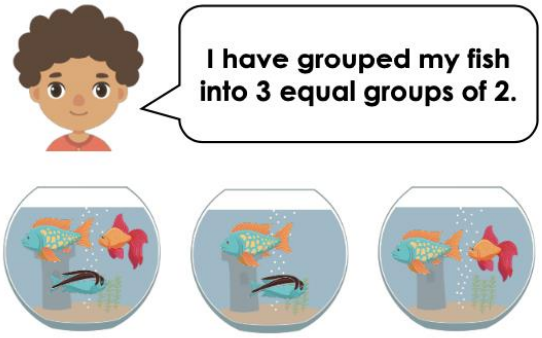

Cassius says,

What mistake has he made? Explain your answer.

D

R

3b.

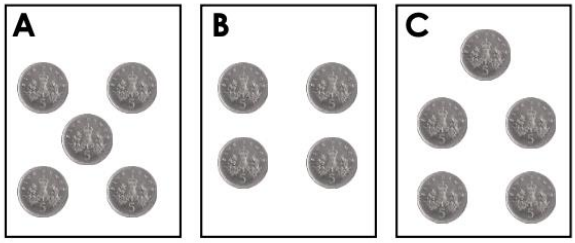

Nadia is counting her pocket money.

She is making equal groups that each have the same amount of money.

Which group is not equal to the others?

D

PS

Challenge

Make Equal Groups – Sharing

1. Amy, John and Cami are selling cookies for a charity event. Match their statements to the possible number of cookies sold to each of their customers.

Amy

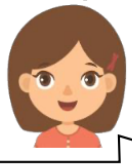

I had 10 cookies and I sold them equally to more than 2 customers.

John

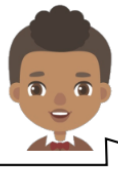

I had 24 cookies and I sold them equally to more than 2 but less than 7 customers.

Cami

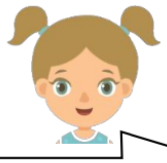

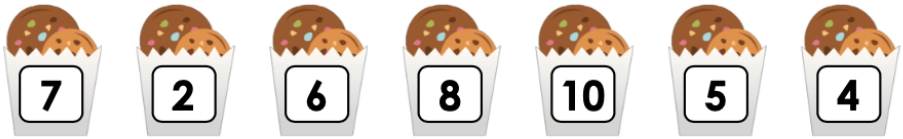

I had 20 cookies. I gave each customer an equal amount but I forgot how many customers I had.

Explore how many cookies the different customers would receive from each person.

DP

2.

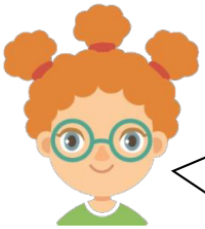

Charles and Kendra are guessing each other's number. They have chosen their number from this number grid.

11	12	13	14	15
21	22	23	24	25
31	32	33	34	35

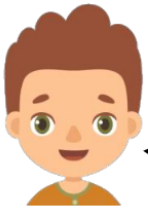

Kendra

My number can be shared into two equal groups and three equal groups.

Charles

My number can be shared into four equal groups.

DP