Year 2 Maths Homework

Write answers in your book.

1.

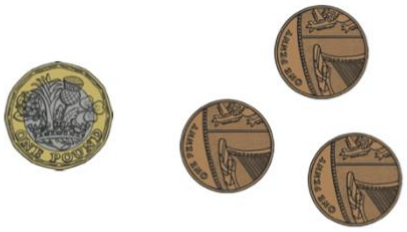

How much money is there altogether?

£ _____ and _____ p

2.

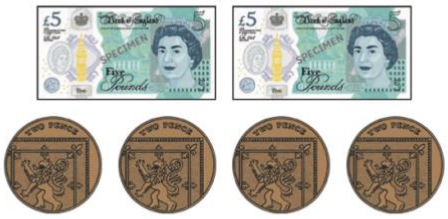

How much money is there altogether?

£ _____ and _____ p

3.

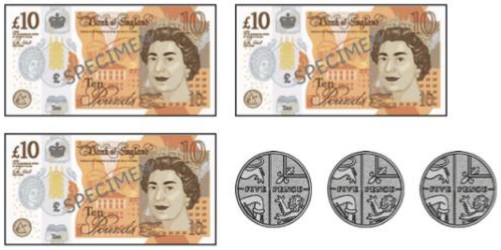

How much money is there altogether?

£ _____ and _____ p

Write the answers in your book

4.

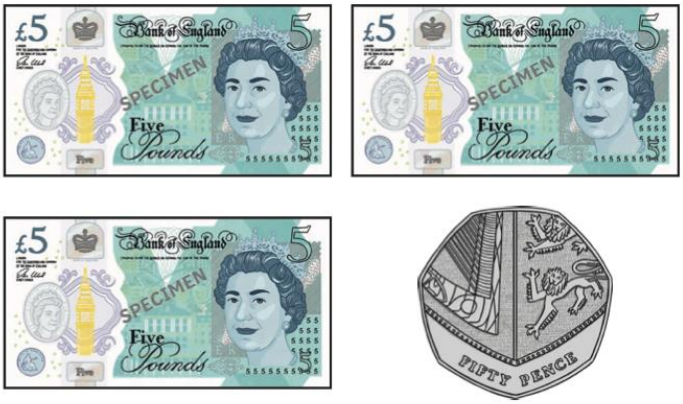

How much money is there altogether?

5. Put these amounts of money in order from least to most then from most to least:

£1 and 12p

£2 and 21p

£2 and 12p

£1 and 21p

6.

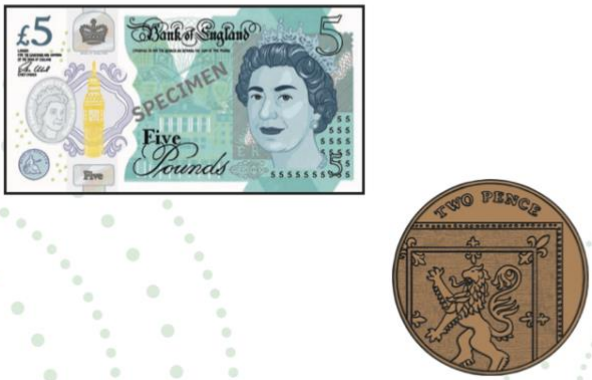

This is **£7**. True or false? Explain why.