Maths Homework Year 1

Write the answers in your book.

1 Less 1 More

Can you find 1 less and 1 more than the number shown?

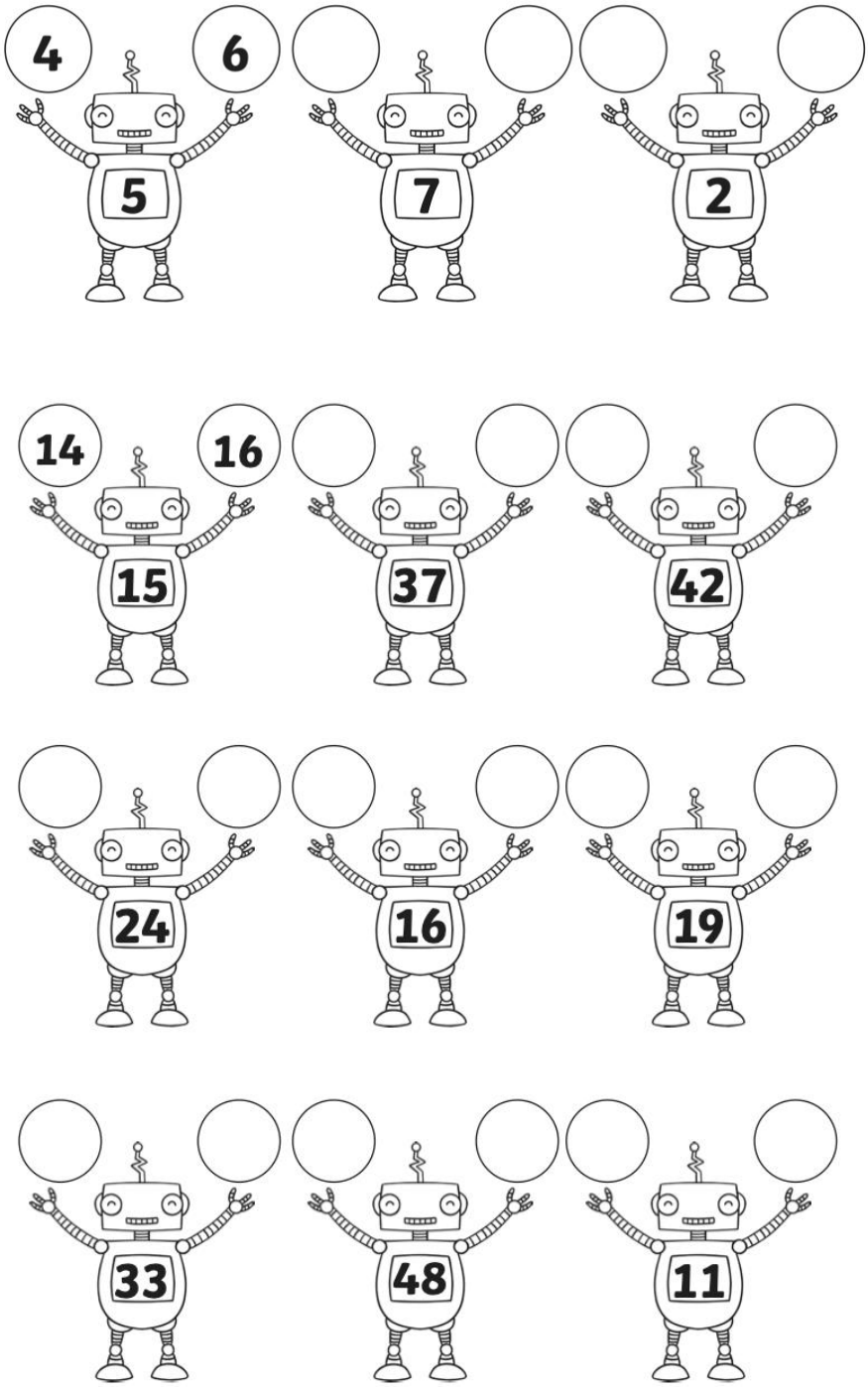

Challenge

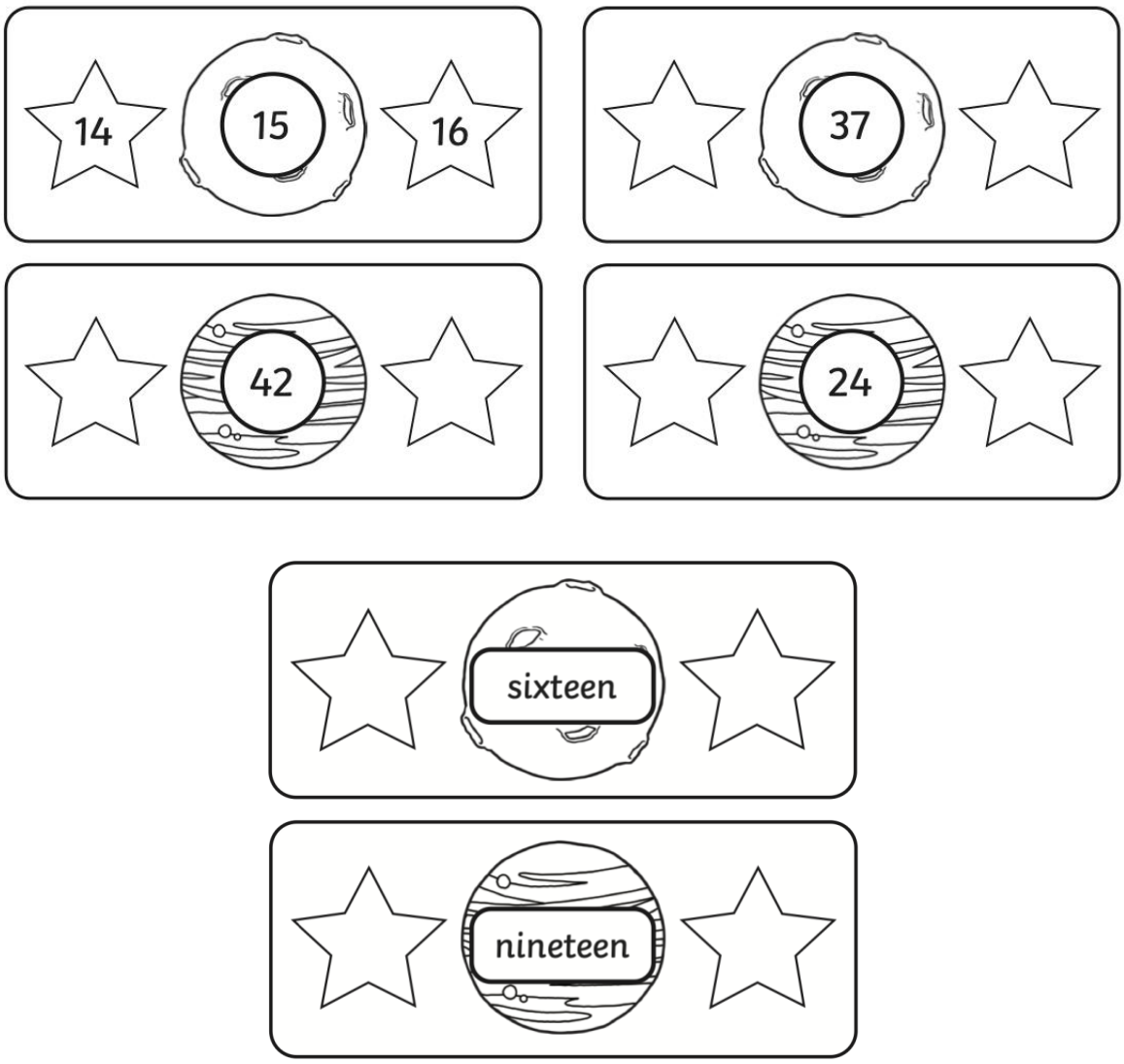