Maths Homework Year 1

Write the answers in your book.

Filling in Missing Numbers on a Number Line

The number lines below are not quite complete. See if you can use a number square or your knowledge of the number system and fill in the missing numbers.

1.	1 2 4 6 7 10
2.	11 13 15 16 17 20
3.	12 15 16 18 19
4.	6 7 9 10 14
5.	11 14 15 16 19

Addition to 20 with a number line

Example:	
14 + 5 = 19	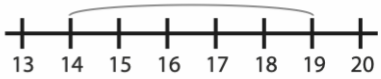

10 + 7 =

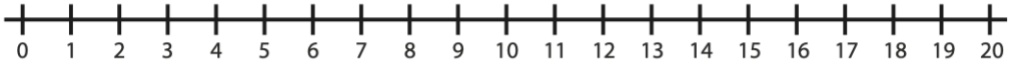

10 + 5 =

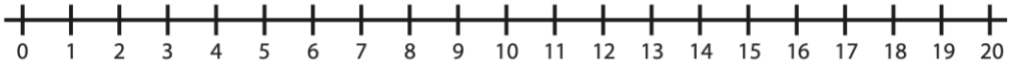

11 + 2 =

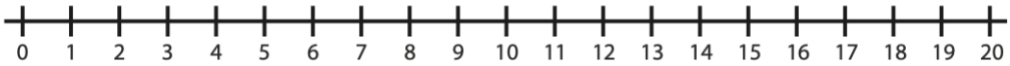

6 + 8 =

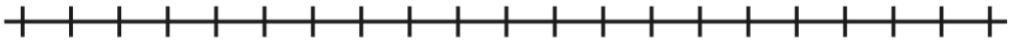

9 + 9 =

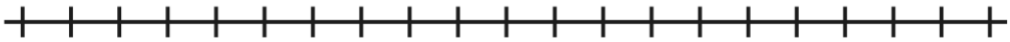

8 + 10 =

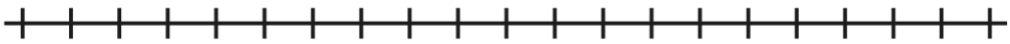