Year 1 – Maths Homework

To help you understand what we have been learning this week I would like you to complete the following questions into your homework book.

I would also like you to spend some time reading with an adult at home and to write this down in the reading record tracking sheet in the front of your homework book.

Remember homework is due in on **WEDNESDAY 14th DECEMBER.**

Answer the following questions in your homework book.

1. Complete these calculations.

3 + 17 = ☐

☐ = 6 + 6

10 – 4 = ☐

☐ = 20 – 1

2. Write the missing symbol to complete each calculation correctly.

+ – =

20 ☐ 5 = 15

10 ☐ 2 + 8

3. Write an addition and a subtraction calculation to match these ten-frames.

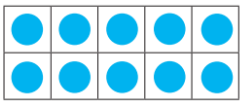

☐ + ☐ = ☐

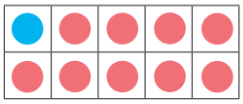

☐ – ☐ = ☐

3 + 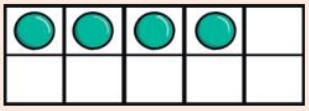 = ☐

9 – 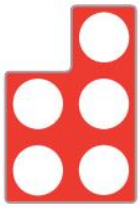 = ☐

10 – 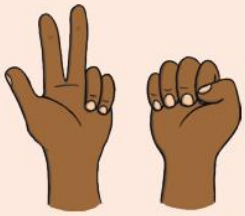 = ☐

6 + 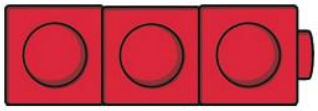 = ☐

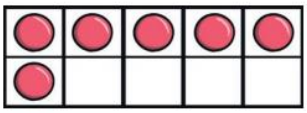

6 + 2 = 10

Fill in the ten-frame and correct the calculation.

_____

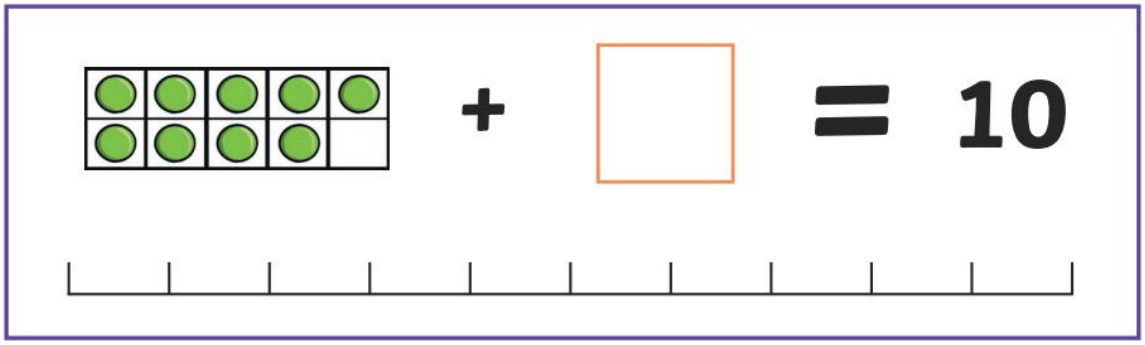

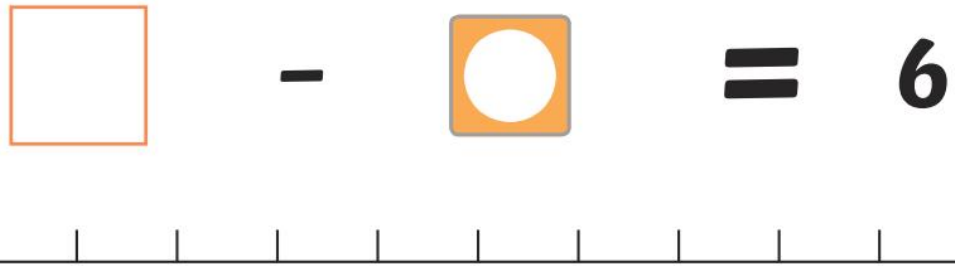

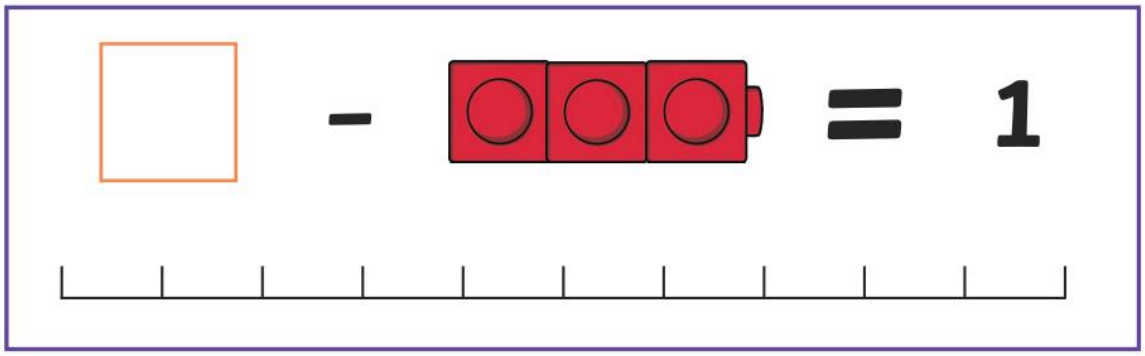

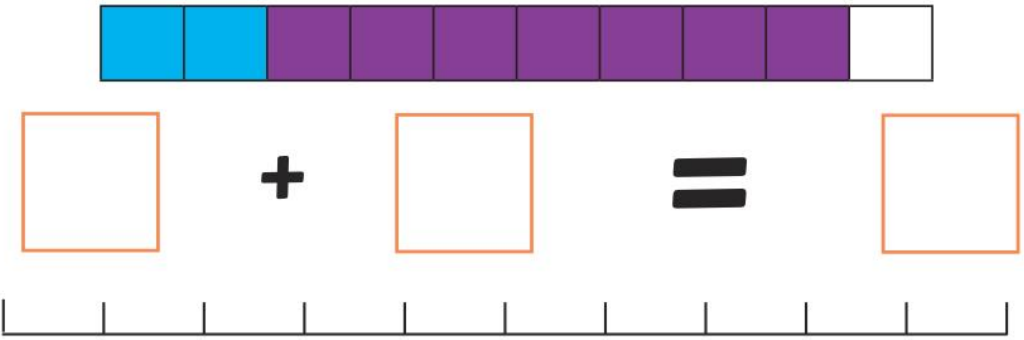

Use the number line to find the missing numbers in the calculations.

17 + 1 = ☐	11 + 5 = ☐
11 + 4 = ☐	6 + 7 = ☐
5 + 12 = ☐	5 + 4 = ☐
15 + 4 = ☐	10 + 10 = ☐
7 + 5 = ☐	6 + 13 = ☐
12 + 4 = ☐	13 + 3 = ☐
5 + 1 = ☐	8 + 9 = ☐
6 + 11 = ☐	15 + 5 = ☐