Year 2 – Maths Homework

To help you understand what we have been learning this week I would like you to complete the following questions into your homework book.

I would also like you to spend some time reading with an adult at home and to write this down in the reading record tracking sheet in the front of your homework book.

Remember homework is due in on **WEDNESDAY 16th NOVEMBER.**

Mixed Addition and Subtraction

1. Match the calculations to the correct answer.

92 – 27	81	84 – 57
65 – 38	27	49 + 16
47 + 34	65	75 – 22
26 + 27	53	39 + 42

VF
HW/Ext

2. Class 5 counted all the vehicles that passed school one afternoon.

Cars	59
Vans	32
Motorbikes	27

A. How many 4-wheeled vehicles altogether? ☐

B. How many more cars than vans? ☐

C. How many more vans than motorbikes? ☐

VF
HW/Ext

3. Carla and Maxine collect marbles. How many marbles do they each have?

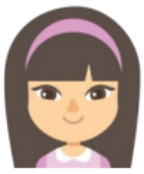

Carla: I have over 30 marbles, but you have 15 more marbles than I do.

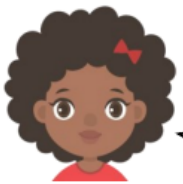

Maxine: We have 95 marbles altogether.

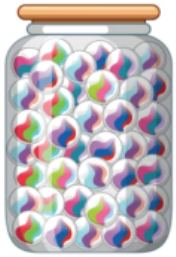

RPS
HW/Ext

Missing Number Problems

1a. Complete the missing numbers.

A. 53 + ☐ = 55 + 4

B. 78 – 5 = 74 – ☐

C. 68 + 7 = ☐ + 9

VF

1b. Complete the missing numbers.

A. 92 + ☐ = 94 + 5

B. 47 – 8 = 46 – ☐

C. 83 + 9 = ☐ + 7

VF

2a. Complete the bar models.

81	
33	48

81	
	45

VF

2b. Complete the bar models.

42	
26	16

42	
28	

VF

3a.

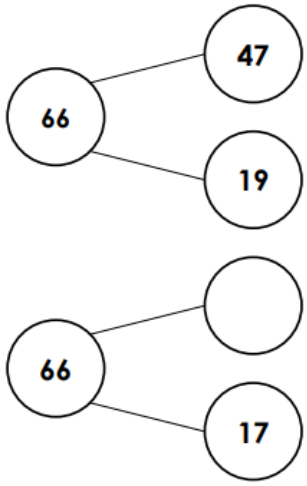

Complete the part-whole models.

VF

3b.

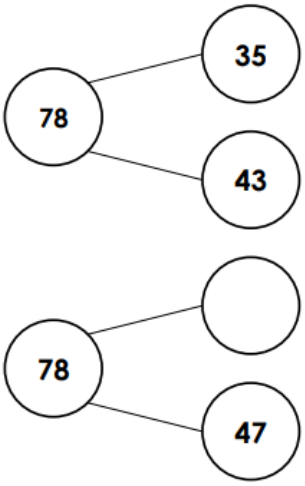

Complete the part-whole models.

VF

Pratice your 3 times table this week and use the sheets below to help you.

3× Table Search

1. Write out your 3x table below

0 × 3 =
1 × 3 =
2 × 3 =
3 × 3 =
5 × 3 =
9 × 3 =
12 × 3 =

3× Table Search

2. Find the sets of 3 numbers from your 3x table number sentences. Colour them in. They may be horizontal, vertical or diagonal. Write the ones you find underneath. One is done for you as an example.

1	5	12	11	3	33	7	3	21	13
7	0	3	20	5	31	8	19	26	17
10	19	4	31	23	3	1	3	3	22
3	5	28	14	41	44	15	5	3	8
30	25	6	8	34	13	12	34	9	3
20	3	29	0	3	0	3	23	37	24
2	28	8	20	25	43	36	41	28	8
13	9	3	27	6	3	18	14	8	16

a. 4 × 3 = 12 _____

b. _____

c. _____

d. _____

e. _____

f. _____

g. _____

h. _____

i. _____

j. _____

k. _____

l. _____