All About Number 3
Number Formation Activity

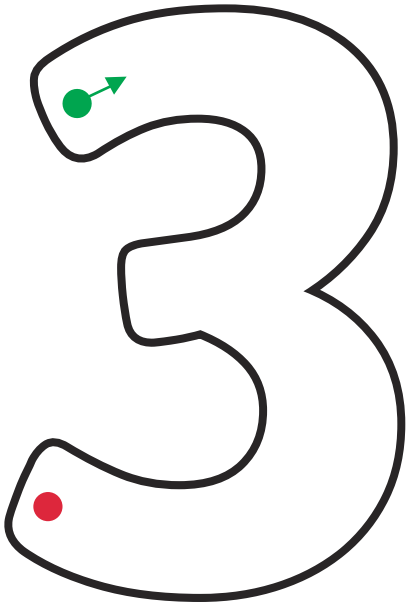

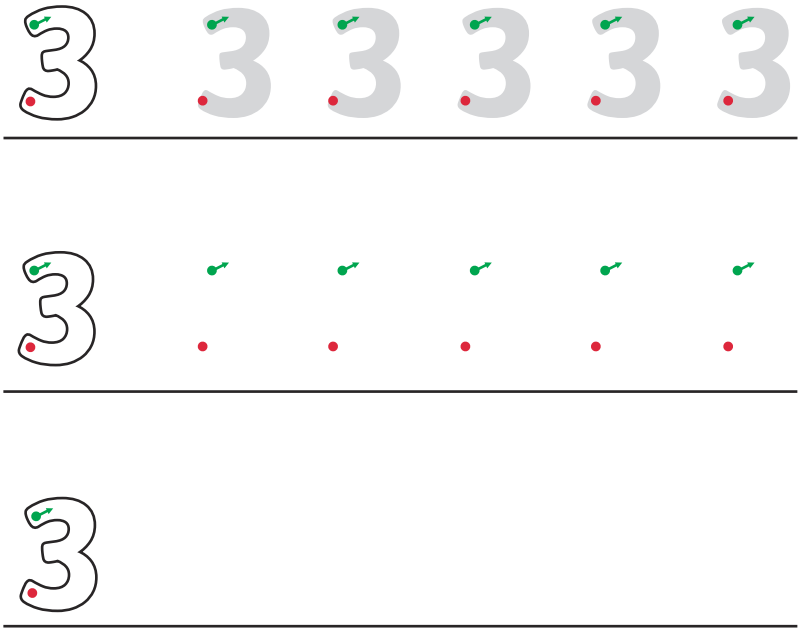

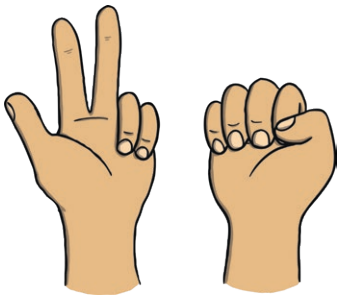

How many fingers are being shown?

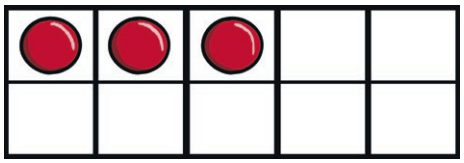

How many counters are in the ten-frame?

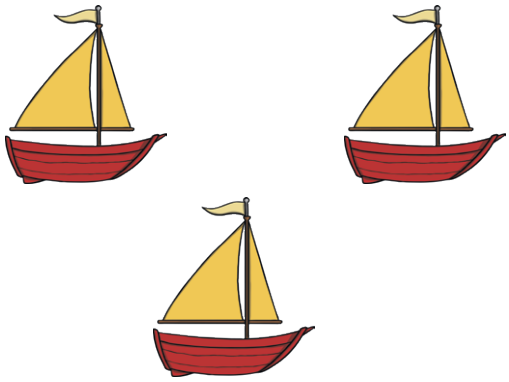

How many boats can you see?

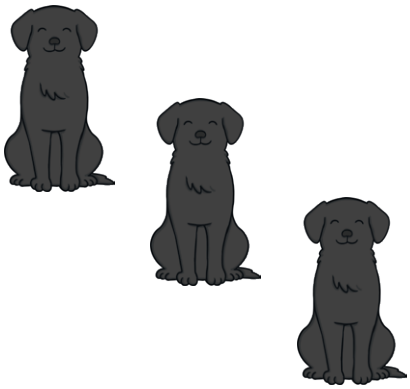

How many dogs are there?

twinkl

visit twinkl.com

twinkl Quality Standard Approved