2/11/22

Year 5/6 Maths Homework

Year 5

Multiplying by 10, 100 and 1000

To multiply whole numbers by 10, 100 and 1000.

1. Complete these sentences by choosing words from the box below.
   You can use a word more than once if necessary.

To multiply by 10, we move each digit _____ place to the _____.

To multiply by 100, we move each digit _____ places to the _____.

To multiply by 1000, we move each digit _____ places to the _____.

one	along	three	right
four	left	two	more

2. Colour the matching goals and footballs. Use a different colour for each pair.
   Use your place value grid to help you if you need to.

88 × 100	5 × 100	193 × 10	533 × 10
5 × 1000	78 × 10	19 × 1000	65 × 100

Comparing and Ordering Fractions

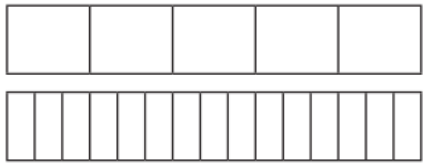

$\frac{2}{5}$ ☐ $\frac{6}{15}$

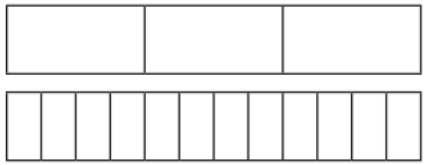

$\frac{2}{3}$ ☐ $\frac{10}{12}$

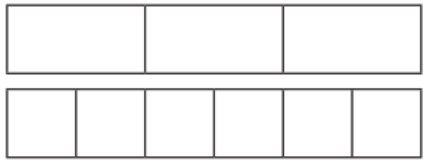

$\frac{2}{3}$ ☐ $\frac{3}{6}$

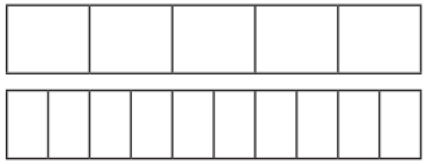

$\frac{3}{5}$ ☐ $\frac{4}{10}$

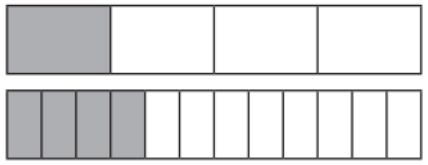

$\frac{\square}{\square}$ ☐ $\frac{\square}{\square}$

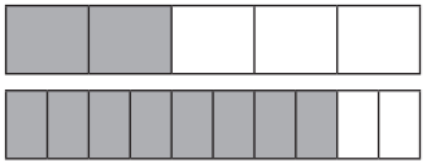

$\frac{\square}{\square}$ ☐ $\frac{\square}{\square}$

Comparing and Ordering Fractions

Use the symbols <, = or > to complete the following:

$\frac{3}{5}$ ☐ $\frac{12}{15}$ $\frac{2}{8}$ ☐ $\frac{4}{16}$

$\frac{2}{3}$ ☐ $\frac{4}{9}$ $\frac{2}{7}$ ☐ $\frac{14}{21}$

$\frac{1}{4}$ ☐ $\frac{4}{16}$ $\frac{2}{5}$ ☐ $\frac{6}{20}$

Draw lines to match the fractions with their equivalent partners:

$\frac{2}{6}$	$\frac{16}{20}$
$\frac{3}{8}$	$\frac{5}{15}$
$\frac{4}{5}$	$\frac{6}{18}$
$\frac{2}{3}$	$\frac{10}{15}$
$\frac{1}{3}$	$\frac{9}{24}$