Multiply and divide by 9

1 Complete the sentences.

a)

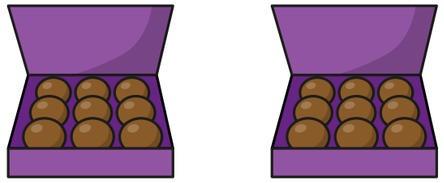

There are ☐ boxes.

There are ☐ chocolates in each box.

There are ☐ chocolates altogether.

2 × 9 = ☐

b)

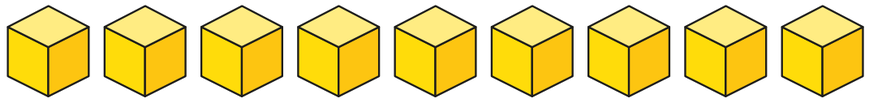

There are ☐ cubes.

There are ☐ faces on each cube.

There are ☐ faces altogether.

☐ × ☐ = ☐

2 There are 9 players in a baseball team.

a) How many players are there in 7 baseball teams?

There are ☐ players in 7 baseball teams.

b) If there are 81 players, how many full teams are there?

There are ☐ full teams.

3

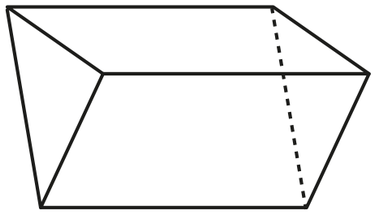

A triangular prism has 9 edges.

Use this information to complete the sentences.

a) 5 triangular prisms have ☐ edges.

b) ☐ triangular prisms have 90 edges.

c) ☐ triangular prisms have 99 edges.

d) 6 triangular prisms have ☐ edges.

© White Rose Maths 2022

4

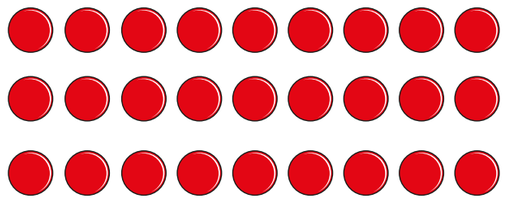

Complete the number sentences to describe the array.

3 × 9 = ☐

9 × ☐ = ☐

☐ ÷ 9 = 3

☐ ÷ ☐ = 9

5

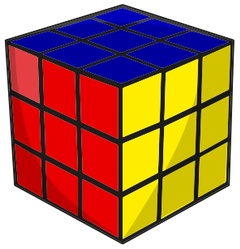

There are 9 coloured squares on each face of a puzzle cube.

How many coloured squares are there on the whole puzzle cube?

☐

6

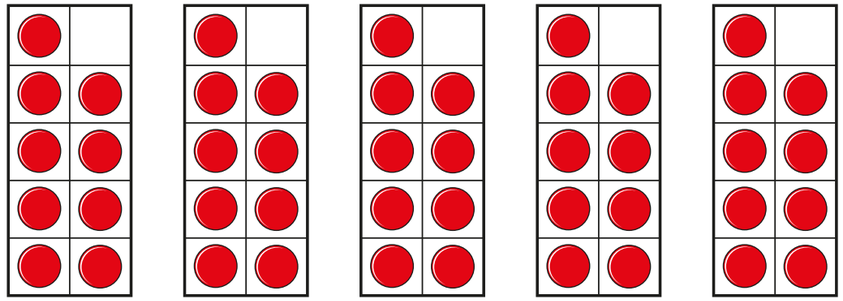

Eva is making groups of 9 on ten frames.

How can Eva work out how many counters she has altogether?

Compare methods with a partner.

7 Here is a number puzzle.

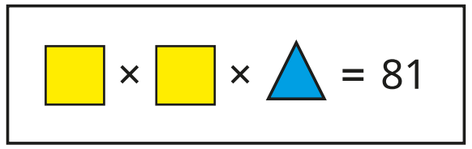

Find three different possible values for the square and the triangle.

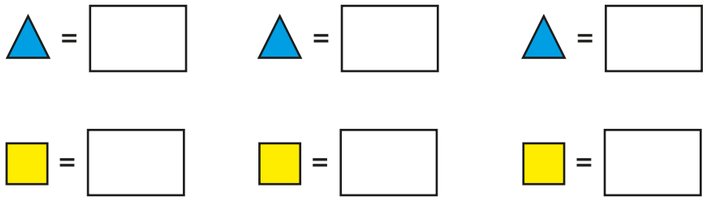

© White Rose Maths 2022