Year 1 – Maths

Write the answers in your homework book.

1.

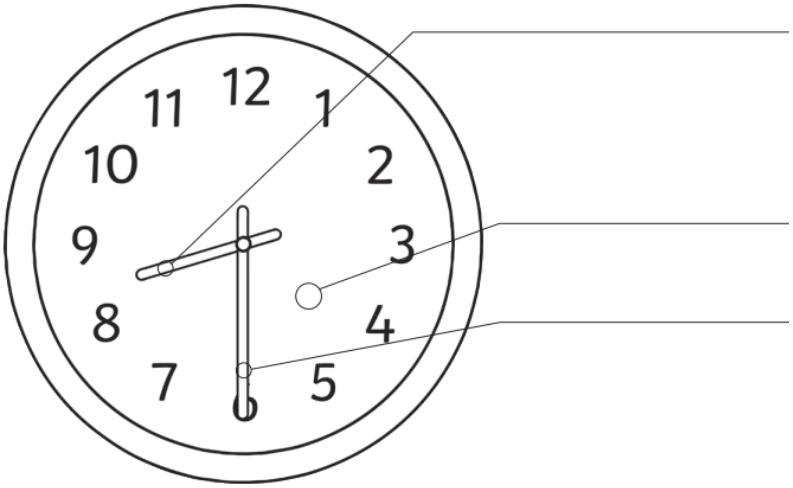

Label the parts of the clock.

Word bank:

hour hand

minute hand

clock face

2.

a) How many minutes are in an hour?

b) How many days in a week?

3. Draw the minute hand for these times.

a)

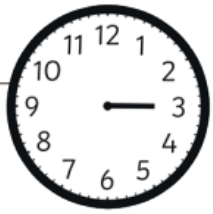

3 o'clock

b)

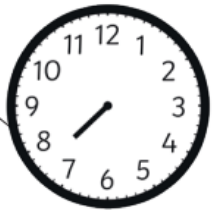

half past 7

c)

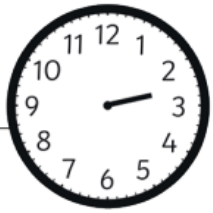

quarter past 2

d)

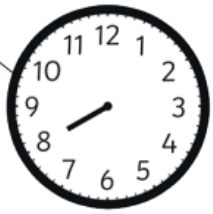

8 o'clock

4. Write in words what time the clocks show.

a)

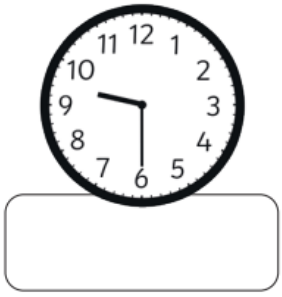

b)

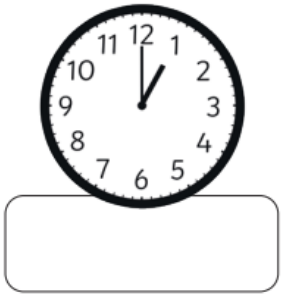

5.

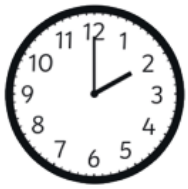

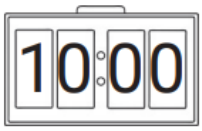

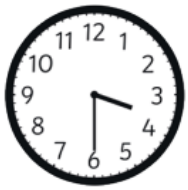

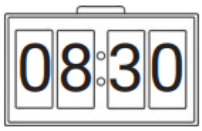

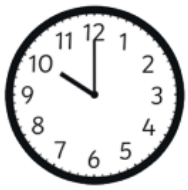

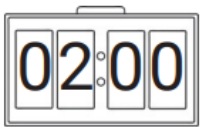

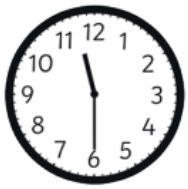

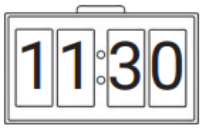

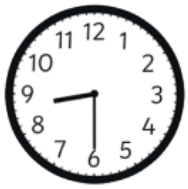

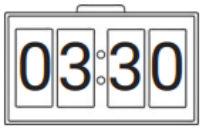

What time is it?

6.

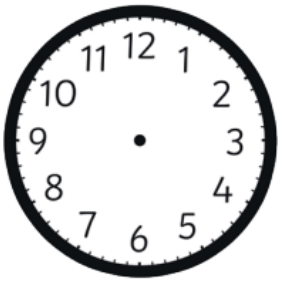

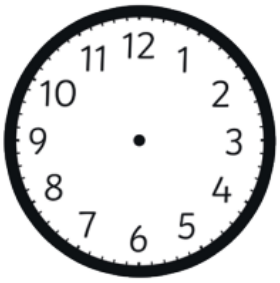

On the clocks below, draw on the hands to show what time you get to school on the left and on the right show what time you finish school.

5 Times Table Activities

1. Count in 5s and colour in the grid:

1	2	3	4	5	6	7	8	9	10
11	12	13	14	15	16	17	18	19	20
21	22	23	24	25	26	27	28	29	30
31	32	33	34	35	36	37	38	39	40
41	42	43	44	45	46	47	48	49	50
51	52	53	54	55	56	57	58	59	60
61	62	63	64	65	66	67	68	69	70
71	72	73	74	75	76	77	78	79	80
81	82	83	84	85	86	87	88	89	90
91	92	93	94	95	96	97	98	99	100

2. Work out these answers:

a) 2 x 5 = _____

b) 4 x 5 = _____

c) 5 x 5 = _____

d) 6 x 5 = _____

e) 7 x 5 = _____

f) 12 x 5 = _____

3. How many space objects are there?

a) 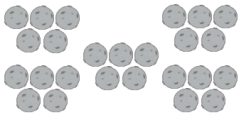 _____ x _____ = _____

b) 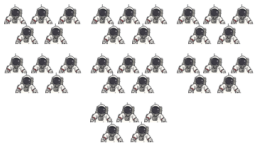 _____ x _____ = _____

c) 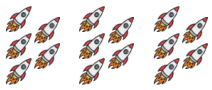 _____ x _____ = _____