Year 1 – Maths

Complete the following in your homework book.

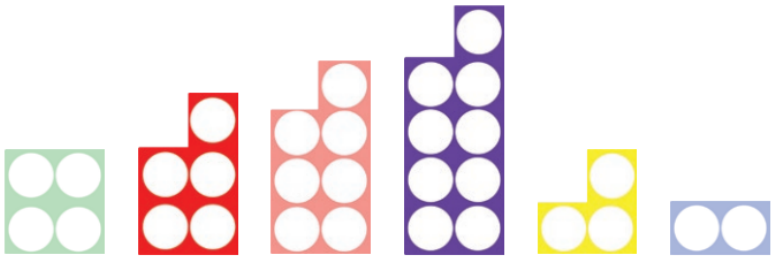

Circle the two number shapes that make 8 when added together.

Calculate the total for each dice roll.

first roll

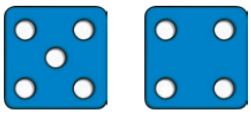

second roll

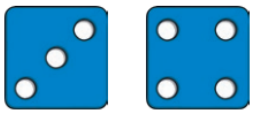

Complete the table.

1 Less	Number	1 More
	5	
0		
		10

Check the calculations and circle the one that is incorrect.

7 = 5 + 2	2 = 10 – 8
3 + 3 = 6	8 – 0 = 0
9 – 1 = 8	2 + 3 = 5

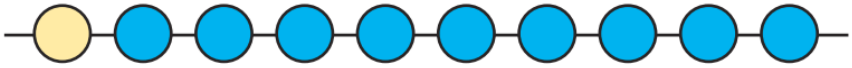

Write a fact family to match the model.

☐ + ☐ = ☐ ☐ + ☐ = ☐

☐ – ☐ = ☐ ☐ – ☐ = ☐

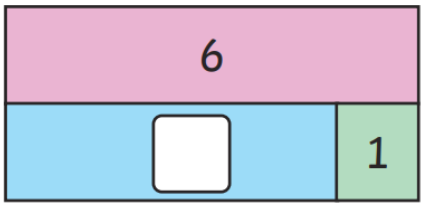

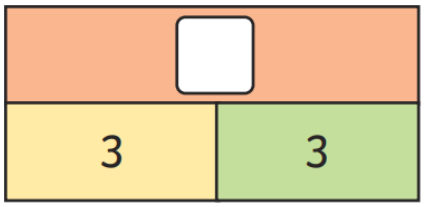

Complete the bar models.

One More, One Less Number Writing Sheet

Write the numbers that come before and after.

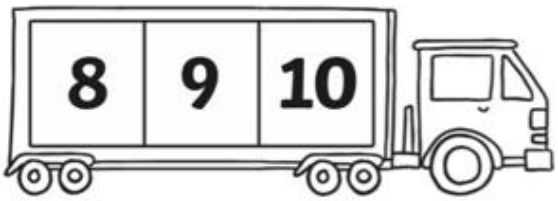

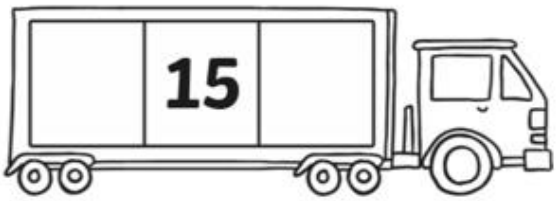

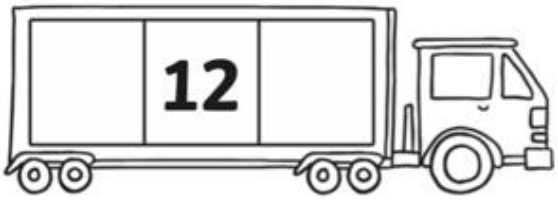

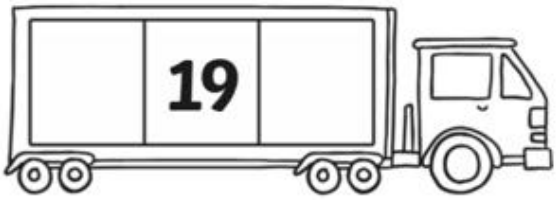

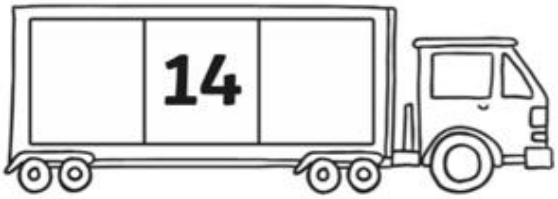

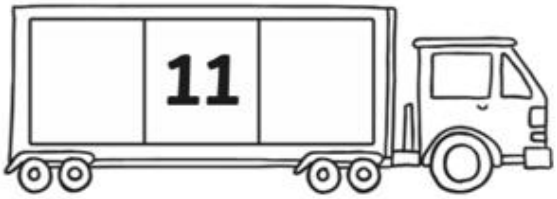

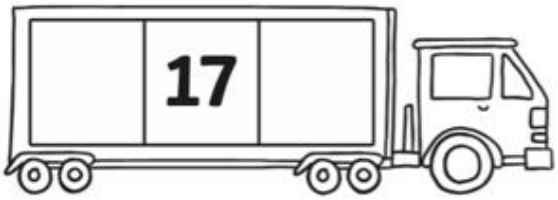

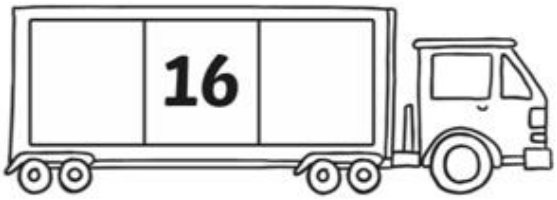

. Add spots to the dominoes to make 7 altogether.

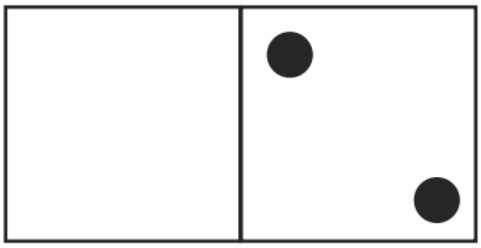

= 7

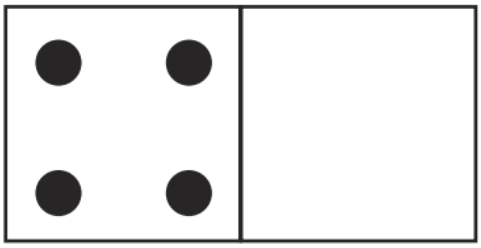

= 7

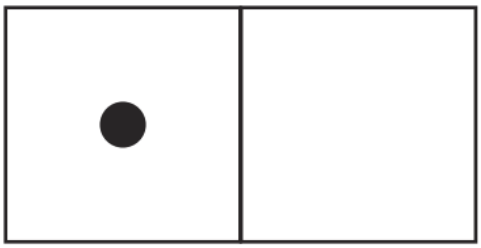

= 7

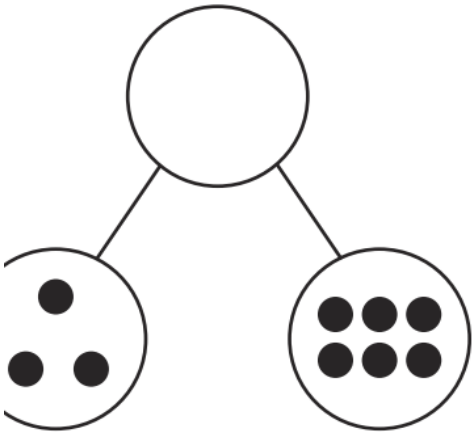

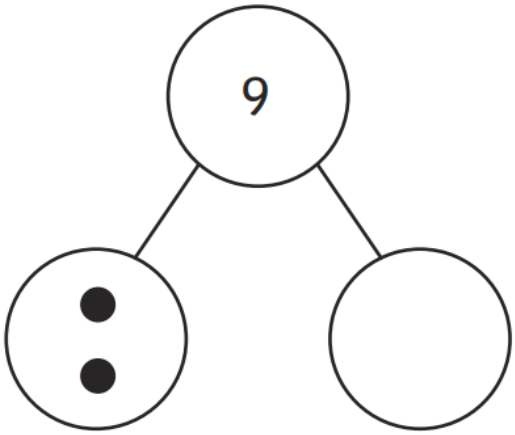

. Complete the part-whole models.