Varied Fluency
Step 2: Ordering Money

National Curriculum Objectives:

Mathematics Year 4: (4M1) Estimate, compare and calculate different measures, including money in pounds and pence

Differentiation:

Developing Questions to support ordering amounts of money in £.p.
Expected Questions to support ordering amounts of money in £.p, includes some conversions where there is more than 1,000p, using numerals only.
Greater Depth Questions to support ordering amounts of money in £.p, includes some conversions where there is more than 1,000p, values presented using numerals and a mixture of numerals and words.

More Year 3 and Year 4 Money resources.

Did you like this resource? Don't forget to review it on our website.

© Classroom Secrets Limited 2019

Ordering Money

1a. Order these amounts from smallest to largest.

£6.53 £5.98

£8.52 £1.72

D 4 VF

Ordering Money

1b. Order these amounts from largest to smallest.

£1.87 £8.96

£3.97 £6.24

D 4 VF

2a. Circle the amount that would complete this sequence.

£2.45 £3.10 £4.20 _____

£1.29 £2.78 £4.29

D 4 VF

2b. Circle the amount that would start this sequence.

_____ £1.12 £2.26 £3.01

£3.54 £1.20 £1.05

D 4 VF

3a. Use >, < and = to compare these amounts.

£8.52 [ ] £7.35

£3.24 [ ] £4.67

£7.65 [ ] £9.81

£6.36 [ ] £6.36

D 4 VF

3b. Use >, < and = to compare these amounts.

£2.65 [ ] £6.52

£3.41 [ ] £1.86

£5.62 [ ] £4.63

£7.53 [ ] £8.74

D 4 VF

4a. True or false? The statement below is correct.

£8.52 [<] £8.25

D 4 VF

4b. True or false? The statement below is correct.

£9.51 [>] £9.15

D 4 VF

CLASSROOM Secrets
© Classroom Secrets Limited 2019

Ordering Money

5a. Order these amounts from smallest to largest.

2,567p	1,489p
5,328p	3,501p

4 VF

Ordering Money

5b. Order these amounts from largest to smallest.

1,352p	4,672p
3,523p	5,102p

4 VF

6a. Circle the amount that would complete this sequence.

£13.42 £14.20 £15.89 _____

1,322p 1,610p 1,589p

4 VF

6b. Circle the amount that would start this sequence.

_____ £22.50 £25.00 £26.29

2,312p 2,266p 2,144p

4 VF

7a. Use >, < and = to compare these amounts.

2,456p		1,452p
£18.97		£42.31
3,543p		£35.43
2,379p		£24.52

4 VF

7b. Use >, < and = to compare these amounts.

2,763p		5,321p
£26.26		£37.64
5,014p		£48.12
£64.32		6,423p

4 VF

8a. True or false? The statement below is correct.

1,656 > £16.65

4 VF

8b. True or false? The statement below is correct.

£12.34 < 1,234p

4 VF

© Classroom Secrets Limited 2019

Ordering Money

9a. Order these amounts from smallest to largest.

2,567p	7,256p
2,765p	Five thousand six hundred and 72p

GD 4 VF

Ordering Money

9b. Order these amounts from largest to smallest.

Three thousand five hundred and 21p	£53.21
£53.12	£52.13

GD 4 VF

10a. Circle the amount that would complete this sequence.

£21.54 | £17.32 | £15.29 | _____

Twenty pounds and 10p | Sixteen pounds and 20p | Thirteen pounds and 43p

GD 4 VF

10b. Circle the amount that would start this sequence.

_____ | £12.32 | £21.99 | £24.56

Twelve pounds and 99p | Ten pounds and 50p | Fifteen pounds and 64p

GD 4 VF

11a. Use >, < and = to compare these amounts.

1,425p		1,452p
£43.21		£42.31
3,672p		£32.67
£28.34		£2,834

GD 4 VF

11b. Use >, < and = to compare these amounts.

3,512p		5,321p
£37.64		£36.74
4,218		£48.12
£18.79		1,987p

GD 4 VF

12a. True or false? The statement below is correct.

Six thousand, four hundred and 32p [>] £64.32

GD 4 VF

12b. True or false? The statement below is correct.

2,789p [=] Twenty seven pounds and 98p

GD 4 VF

CLASSROOM Secrets
© Classroom Secrets Limited 2019

Varied Fluency
Ordering Money

Developing
1a. £1.72, £5.98, £6.53, £8.52
2a. £4.29
3a. >, <, <, =
4a. False, >

Expected
5a. 1,489p, 2,567p, 3,501p, 5,328p
6a. 1,610
7a. >, <, =, <
8a. False, <

Greater Depth
9a. 2,567p, 2,765p, Five thousand six hundred and 72p, 7,256p
10a. Thirteen pounds and 43p
11a. <, >, >, =
12a. False, =

Varied Fluency
Ordering Money

Developing
1b. £8.96, £6.24, £3.97, £1.87
2b. £1.05
3b. <, >, >,<
4b. True

Expected
5b. 5,102p, 4,672p, 3,523p, 1,352p
6b. 2,144
7b. <, <, >, >
8b. False, =

Greater Depth
9b. £53.21, £53.12, £52.13, Three thousand five hundred and 21p.
10b. Ten pounds and 50p
11b. <, >, <, <
12b. False, <

© Classroom Secrets Limited 2019