Summer-Year 3&4 Homework – Week 1

**Homework is due in on every Wednesday, please complete it in your red homework books and hand it in on time.

** YEAR 3&4 MATHS: In Maths this week, Year 3&4 has been learning to make a whole. Please complete the questions in the pages below. Feel free to challenge yourself and attempt the trickier

questions

Make a Whole

1. Circle the number which makes a whole when added to the hundredths shaded in each number square.

A

0.9

0.2

0.8

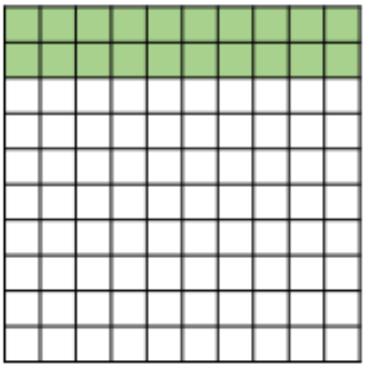

B

0.7

0.4

0.3

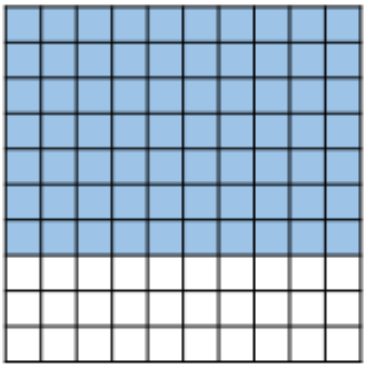

VF
HW/Ext

2. Match the numbers below to make a whole.

0.6	0.2
0.1	0.9
0.5	0.4
0.8	0.7
0.3	0.5

VF
HW/Ext

3. Circle the odd one out below.

A.
0.5 + 0.5

B.

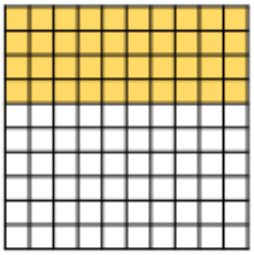

+

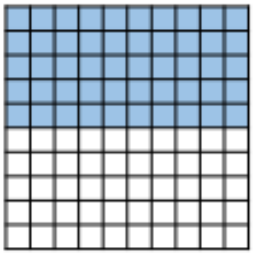

C.
0.9 + 0.1

Explain your reasoning.

RPS
HW/Ext

Make a Whole

4. Circle the number which makes a whole when added to the hundredths shaded in each number square.

A

0.54

0.64

0.45

0.46

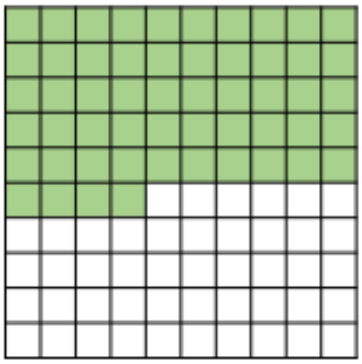

B

0.86

0.32

0.68

0.58

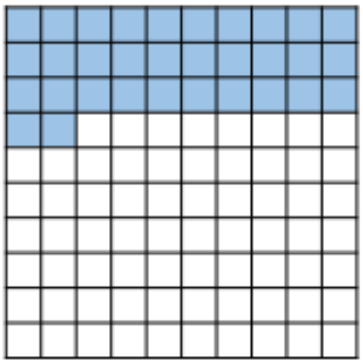

VF
HW/Ext

5. Match the numbers below to make a whole.

0.72	0.57
0.19	0.14
0.43	0.28
0.86	0.75
0.25	0.81

VF
HW/Ext

6. Circle the odd one out below.

A.
0.92 + 0.08

B.

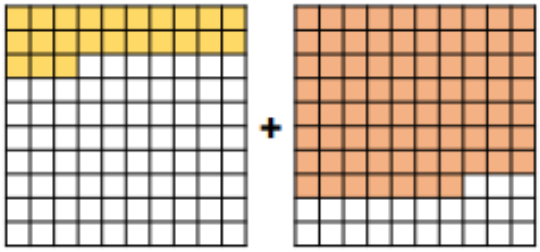

C.
0.16 + 0.74

Explain your reasoning.

RPS
HW/Ext

Make a Whole

7. Circle the number which makes the whole number 2 when added to the value shown in each number square.

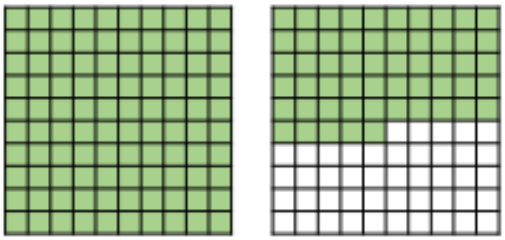

A

1.55 0.45 0.55 1.45 1.54

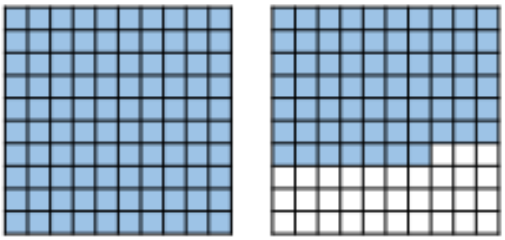

B

1.77 0.77 1.33 0.43 0.33

VF
HW/Ext

8. Match the numbers below to make the whole number 3.

1.26	0.19
0.94	1.25
2.38	0.62
1.75	1.74
2.81	2.06

VF
HW/Ext

9. Circle the odd one out below.

A.
5.13 + 1.97

B.

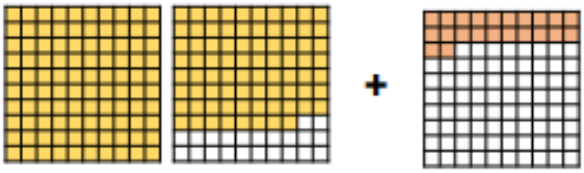

C.
4.46 + 3.54

Explain your reasoning.

RPS
HW/Ext