Year 2

This week we have finished off our fraction's topic. Have a go at these fun fraction activities.

Fractions Maze – Halves and Quarters

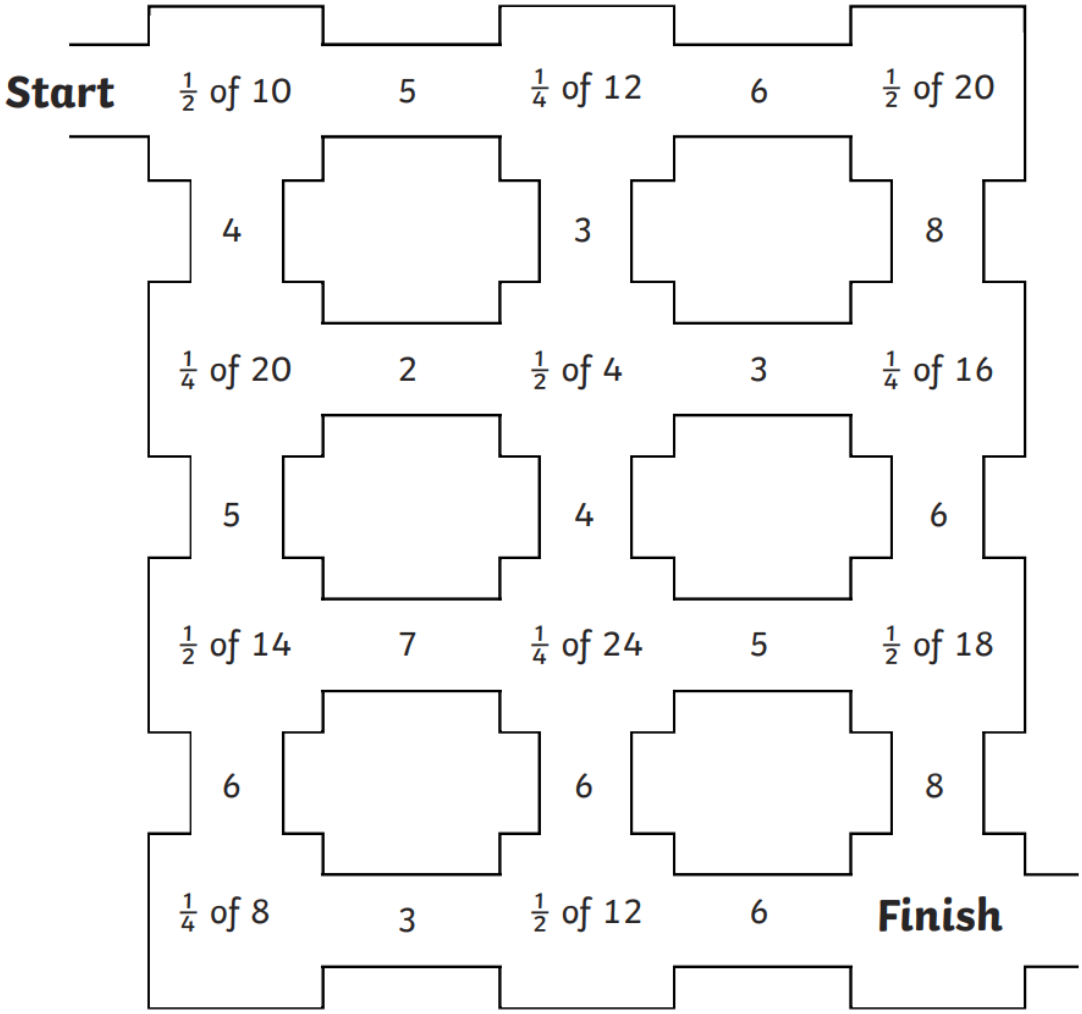

Fractions

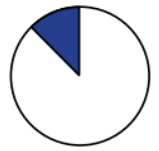

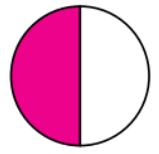

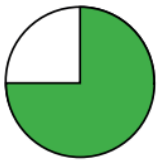

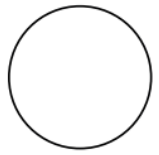

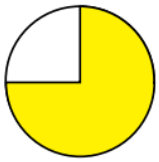

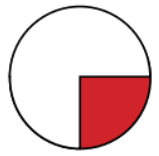

Cut out the fractions on the next page. Stick them into the correct boxes below. Remember to write the fraction name underneath.

Vocabulary: Quarter Whole Half

$\frac{1}{4}$

.....

$\frac{1}{2}$

.....

1

.....

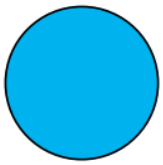
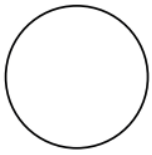
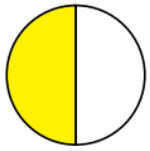
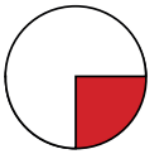
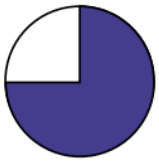
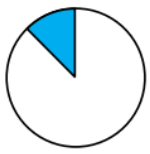

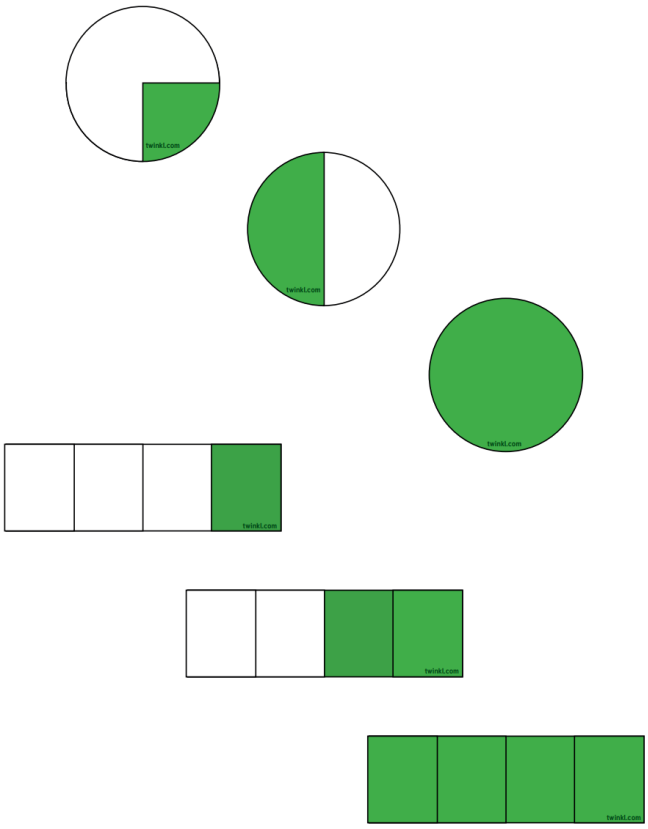

1.

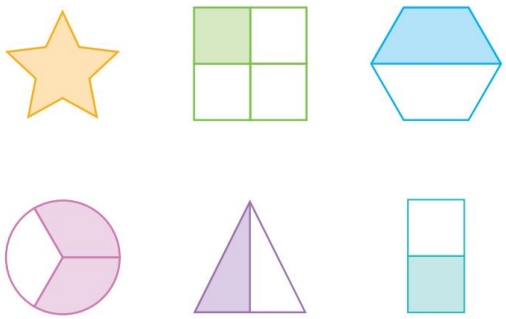

Circle the images that represent a half.

2.

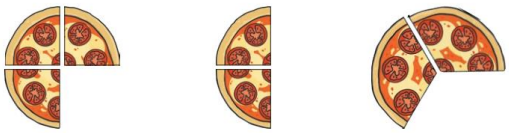

Santiago ate one-quarter of his pizza. Circle the leftover pizza that belongs to Santiago.

3.

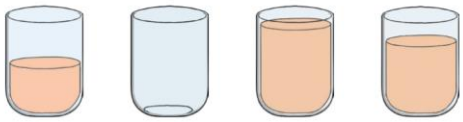

Circle the container that is half full.

4.

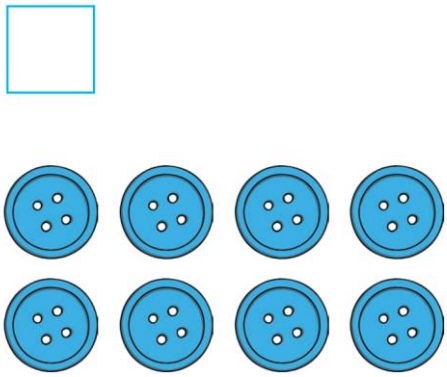

Find the value of one-quarter of 8.

5.

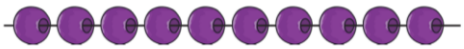

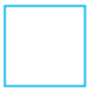

Max has half the amount of beads that Lucy has?

How many beads does Max have?

Lucy's beads:

Max's Beads:

_____

6.

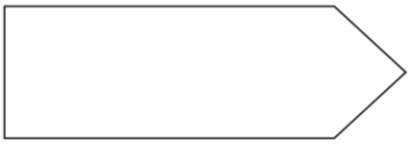

Shade half of the shape.

7.

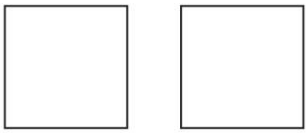

Find two different ways of splitting a square into quarters.

8.

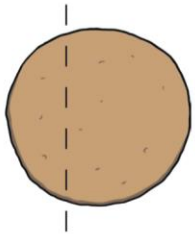

Amy cut her biscuit in half to share with her friend Sam.

Explain why Sam thinks Amy has done it wrong.

_____

_____