Maths Homework – EYFS

During the holidays try to complete as many challenges as you can.

Please draw and write in your red homework books.

EYFS Maths Activity Mat: Number Bonds to 5

Complete the part-whole model.

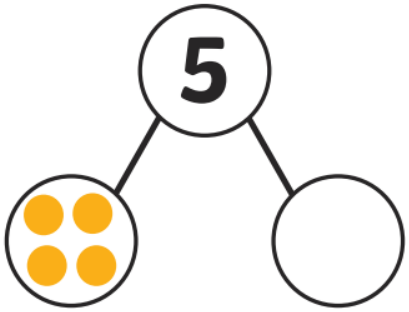

Draw some frogs on the other log to make 5.

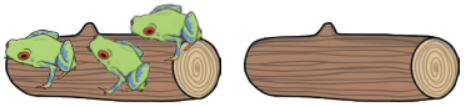

How many frogs did you add?

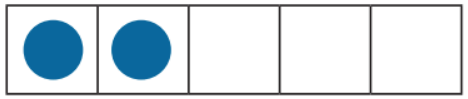

Draw some red counters on the five-frame so it has 5 counters in total.

How many counters did you add to the five-frame?

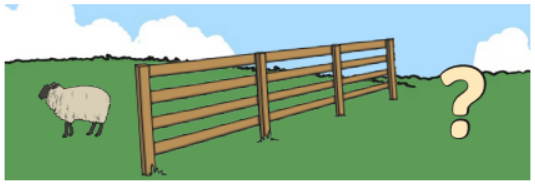

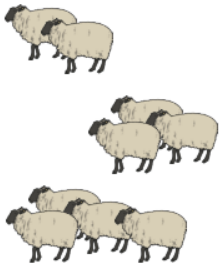

A farmer had 5 sheep. 1 sheep is the first field. Circle the number of sheep that should be in the second field.

EYFS Maths Activity Mat: Counting to 9 and 10

Draw 9 counters on the ten-frame.

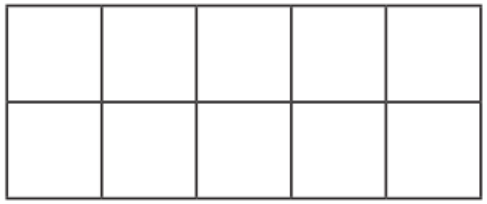

Nico put 10 shells on his sandcastle. Circle Nico's sandcastle.

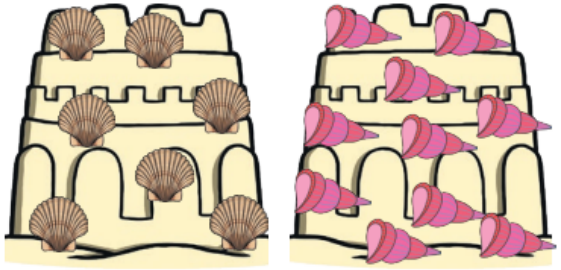

Draw 10 stars in the sky.

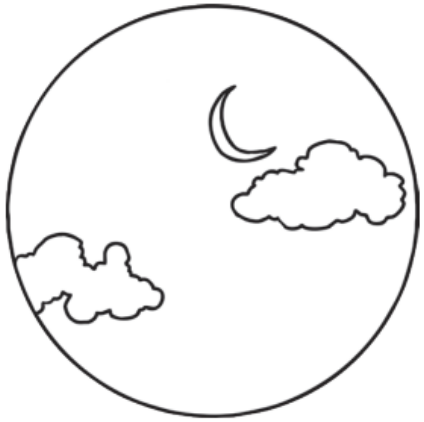

Can you find the domino with 9 spots? Circle it.

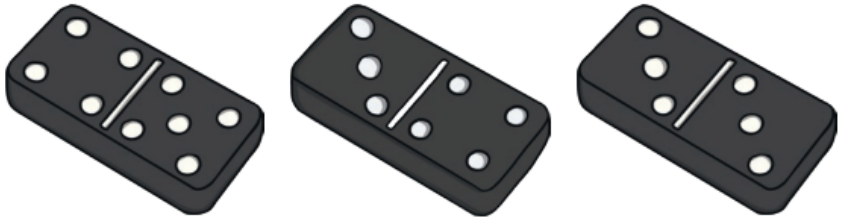

EYFS Maths Activity Mat: Combining Two Groups

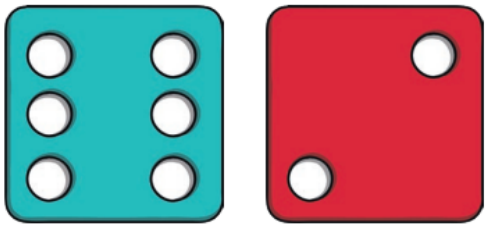

Akhil rolled 2 dice. What did he score altogether?

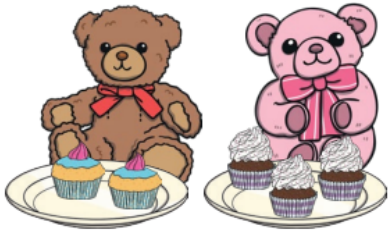

The teddies counted their cupcakes. How many do they have altogether?

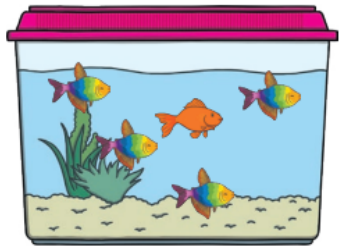

I have 4 rainbow fish and 1 goldfish. How many fish do I have altogether?

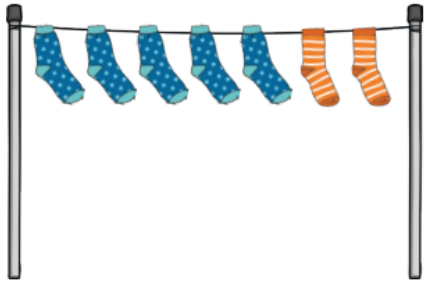

Johara put her socks out to dry. 5 are blue and 2 are orange. How many socks does Johara have altogether?

EYFS Maths Activity Mat: Number Bonds to 10

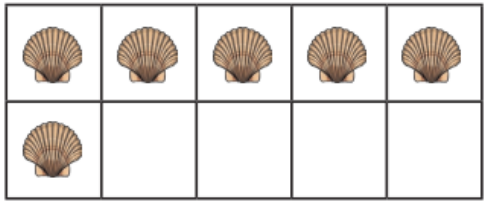

Draw some more shells to make 10 in total.

How many shells did you add?

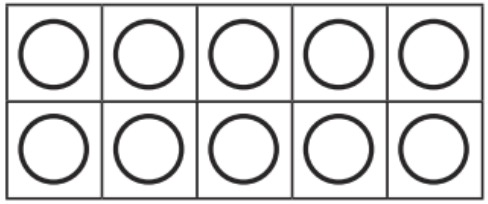

Choose two colours. Colour in the counters.

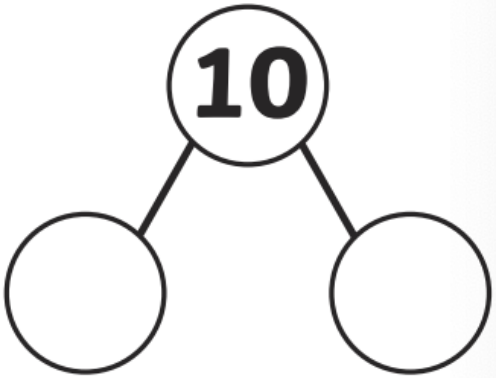

Can you finish the number sentence?

+ = 10

Add 2 numbers to the part-whole model to make it correct.

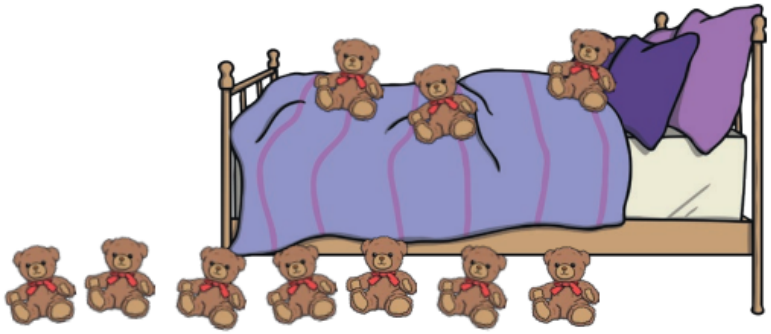

There were 10 teddies in the bed and 7 fell out. How many are left in bed?

EYFS Maths Activity Mat: 2D Shapes

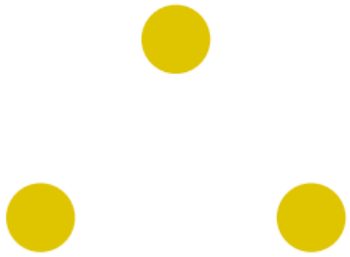

Join the dots.

What shape have you made?

_____

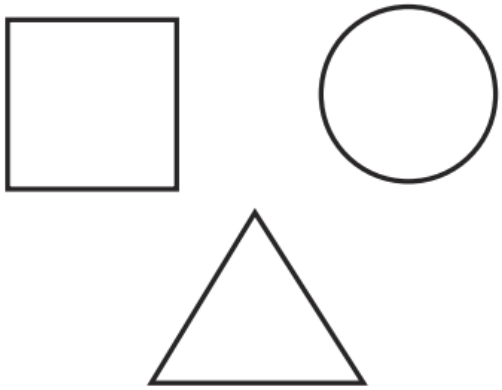

Colour in the square.

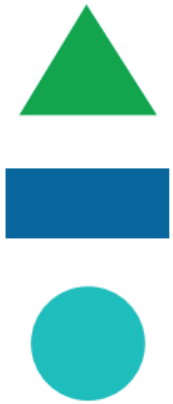

Match the shapes to their name.

rectangle

circle

triangle

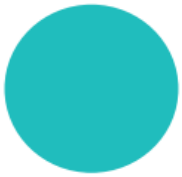

Can you write a fact about this shape?

_____

_____

EYFS Maths Activity Mat

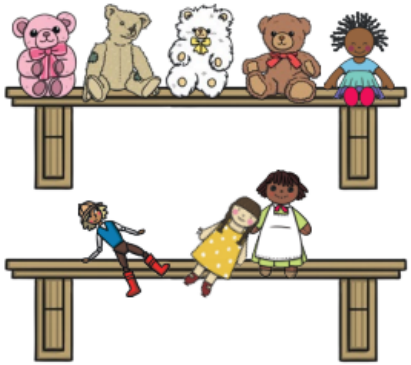

Jill sat her toys on 2 shelves.
How many toys does she have altogether?

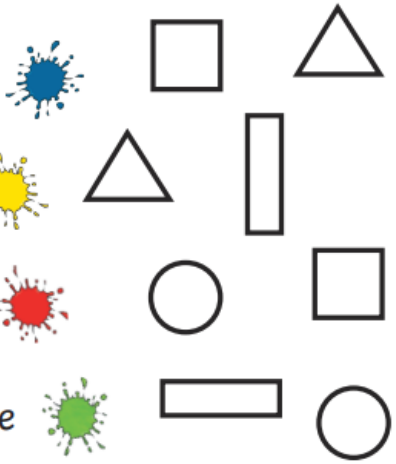

Colour the shapes.

triangle

circle

square

rectangle

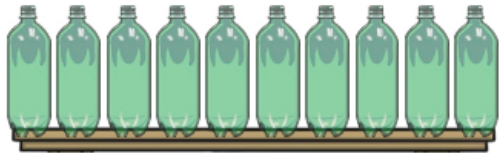

The were 10 green bottles sitting on the wall. Some fell off. There were 5 left on the wall. How many fell off?

5 + ☐ = 10

Complete the number sequence.

6	7	8		10