01/04/22

# Year 5/6 Maths Homework

- Year 5/6

1.

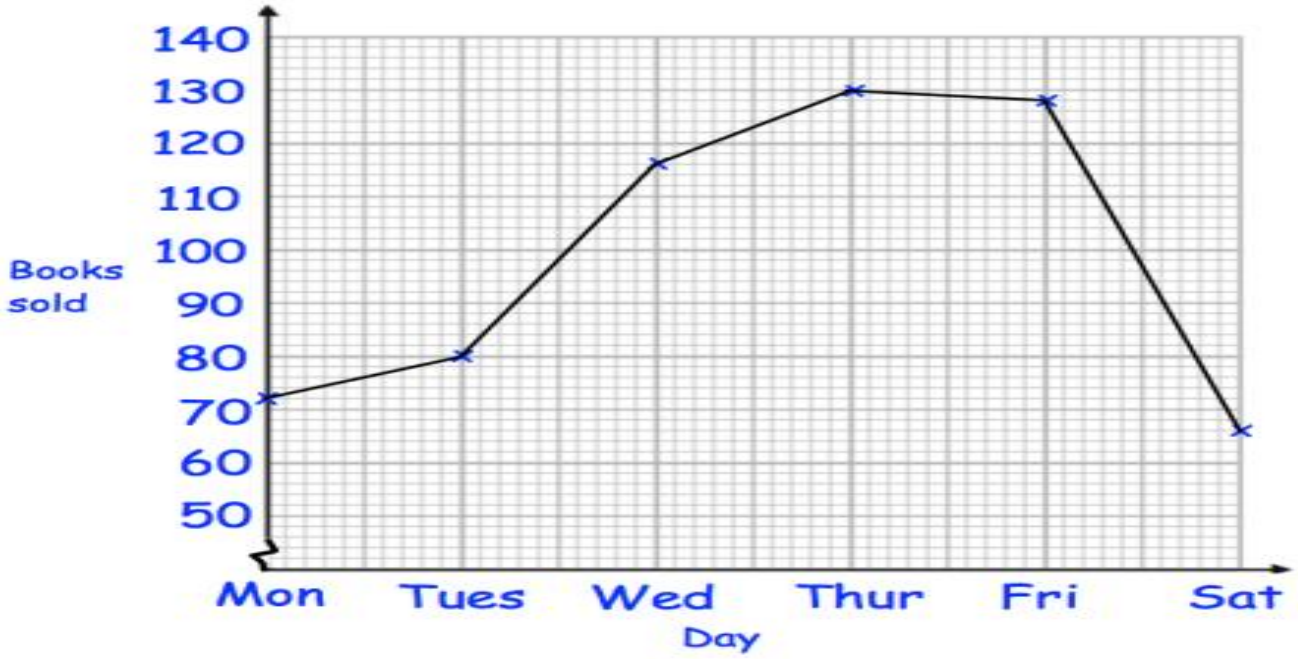

Below is a line graph that shows how many books are sold in a charity shop over one week.

(a) On which day did the charity shop sell the most books?

.....
(1)

(b) On which day did the charity shop sell the least books?

.....
(1)

(c) How many books were sold on Tuesday?

.....
(1)

2.

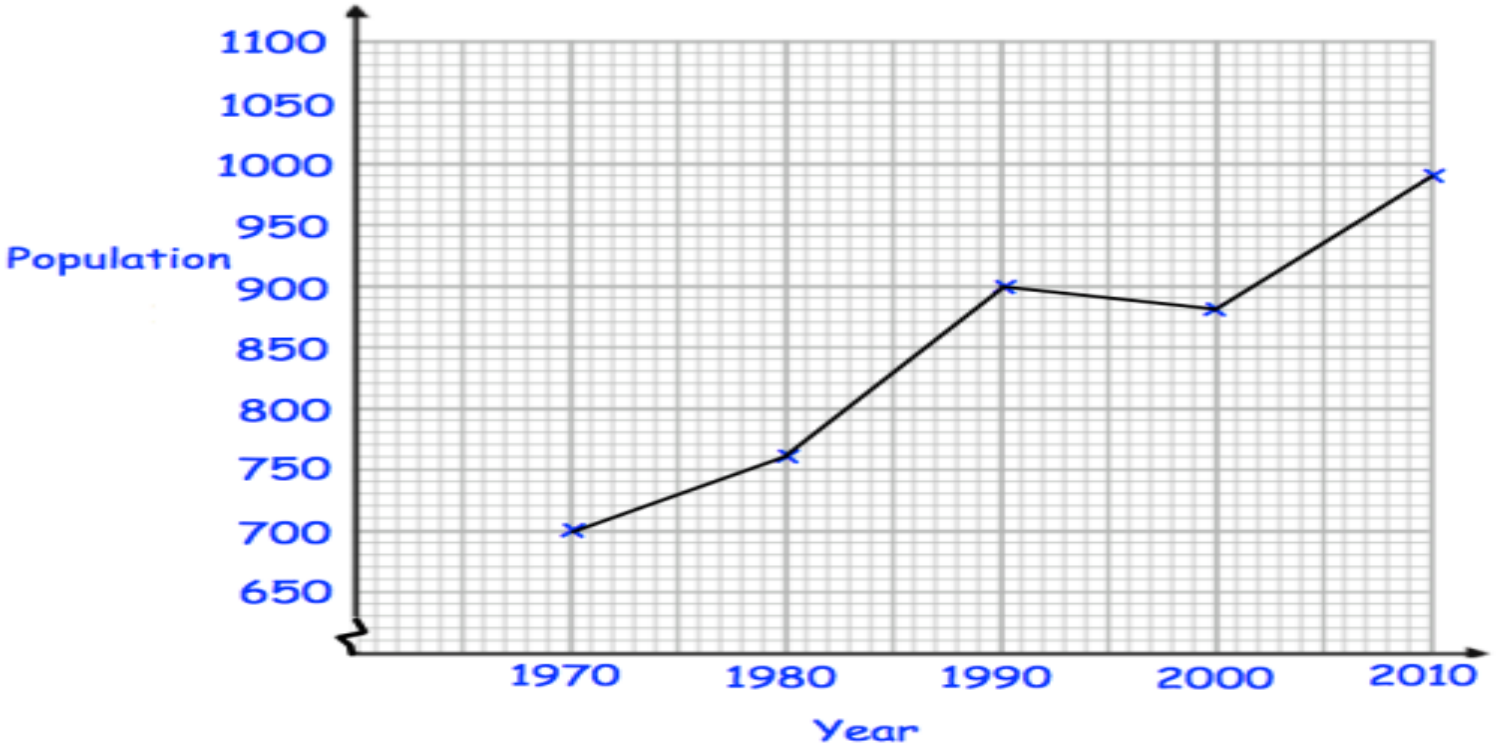

Below is a line graph that shows the population of a village.

(a) What was the population in 1980?

.....
**(1)**

(b) In which year was the population 700?

.....
**(1)**

The population is expected to increase by 120 by 2020.

(c) Work out the expected population in 2020.

.....
**(2)**