16/03/22

Year 5/6 Maths Homework

- Year 5

Area of a Rectangle

T1L1S1

Find the area of each rectangle.

1)

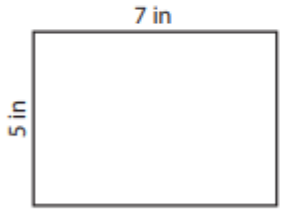

Area = ( )

2)

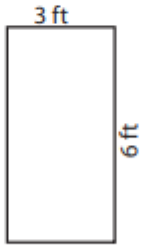

Area = ( )

3)

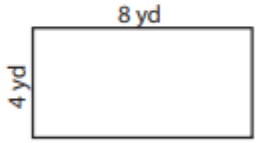

Area = ( )

4)

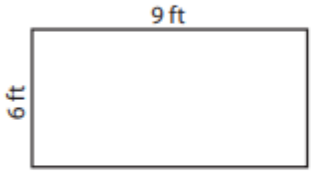

Area = ( )

5)

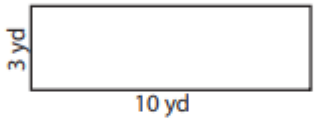

Area = ( )

6)

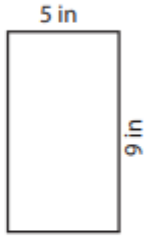

Area = ( )

7)

8)

9)

- Year 6

Question 1: Find the area of each triangle.

(a)

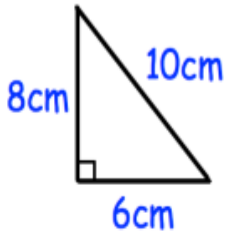

(b)

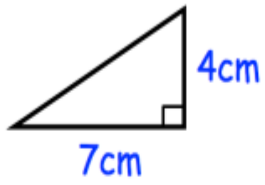

(c)

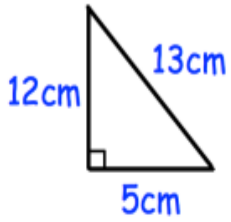

(d)

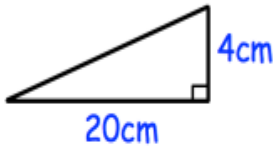

(e)

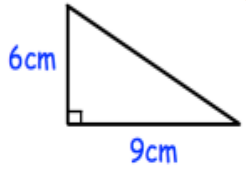

(f)

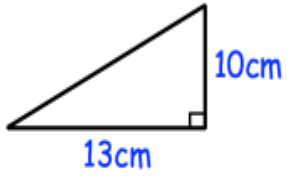

Question 2: Find the area of each triangle.

(a)

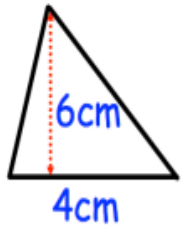

(b)

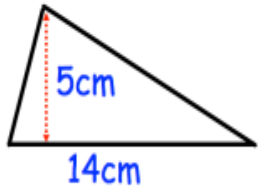

(c)

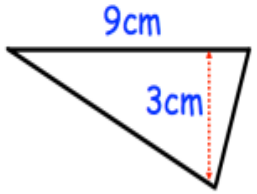

(d)

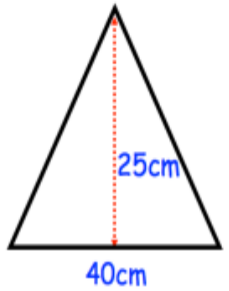

(e)

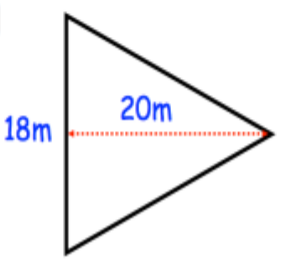

(f)

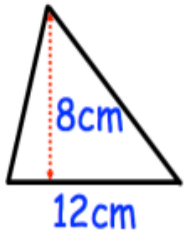