Y3 & 4 HOMEWORK

Due: Tuesday 27th April 2021

SPELLINGS

Spelling Test on Thursday.

1. EMPIRE
2. CENTURY
3. BRITAIN
4. Trade
5. Inventions
6. Inventors
7. Plantation
8. Growth
9. Fractions
10. QUARTER

MATHS

Y3: Complete questions 1a-5b in your books. Please show your working out clearly.

Y4: Complete questions 1a-7b

I will go over all these questions with you on Friday. If you do struggle over the weekend, then please inform me on Monday and we can look at the questions together.

Count in Tenths

1a. Use the clues given to find the missing fraction.

I start on $\frac{2}{10}$.
I count forwards $\frac{3}{10}$.
Then I count forwards $\frac{2}{10}$.
What fraction do I end on?

D

PS

Count in Tenths

1b. Use the clues given to find the missing fraction.

I start on $\frac{1}{10}$.
I count forwards $\frac{2}{10}$.
Then I count forwards $\frac{3}{10}$.
What fraction do I end on?

D

PS

2a.

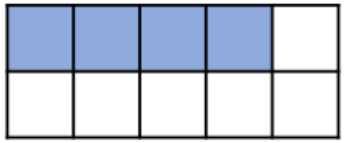

Esme has shaded a ten frame to show tenths.

She thinks that if she shades one more box, she will have $\frac{5}{10}$ altogether.

Is she correct? Explain how you know.

2b.

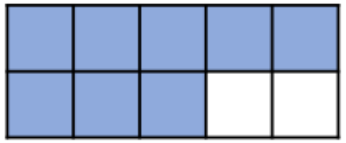

Mia has shaded a ten frame to show tenths.

She thinks that if she shades one more box, she will have $\frac{8}{10}$ altogether.

Is she correct? Explain how you know.

3a. Eve and Kian are looking at two statements.

A. $\frac{1}{10}$ more than $\frac{4}{10}$ is $\frac{14}{10}$.

B . $\frac{4}{10}$ more than $\frac{2}{10}$ is $\frac{6}{10}$.

Which statement is true? Explain why.

D

R

3b. Ivy and Ismail are looking at two statements.

A. $\frac{3}{10}$ more than $\frac{2}{10}$ is $\frac{6}{10}$.

B. $\frac{2}{10}$ more than $\frac{6}{10}$ is $\frac{8}{10}$.

Which statement is true? Explain why.

D

R

4a. Use the clues given to find the missing fraction.

I count forwards two tenths.

My answer is $\frac{12}{10}$.

What fraction did I start with?

E

PS

4b. Use the clues given to find the missing fraction.

I count forwards four tenths.

My answer is $\frac{13}{10}$.

What fraction did I start with?

E

PS

5a.

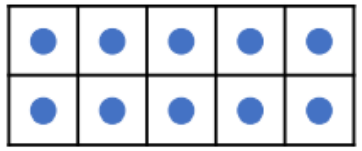

Kay is using counters to show tenths.

She thinks that if she adds one more counter, she will have $\frac{12}{10}$ altogether.

Is she correct? Explain how you know.

5b.

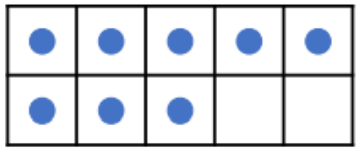

Sasha is using counters to show tenths.

She thinks that if she adds three more counters, she will have $\frac{5}{10}$ altogether.

Is she correct? Explain how you know.

6a. Sara and Nia are looking at two statements.

A. Six tenths less than $\frac{11}{10}$ is $\frac{16}{10}$.

B. $\frac{5}{10}$ less than $\frac{12}{10}$ is seven tenths.

Which statement is true? Explain why.

6b. Maisie and Kai are looking at two statements.

A. Three tenths less than $\frac{12}{10}$ is $\frac{9}{10}$.

B. $\frac{4}{10}$ less than $\frac{13}{10}$ is ten tenths.

Which statement is true? Explain why.

7a. Use the clues given to find the missing fraction.

I count forwards $\frac{6}{10}$.

I count backwards nine tenths.

My answer is $1\frac{4}{10}$.

What fraction did I start with?

7b. Use the clues given to find the missing fraction.

I count backwards ten tenths.

I count forwards seven tenths

My answer is $1\frac{2}{10}$.

What fraction did I start with?

HANDWRITING PRACTISE

Aa

In your handwriting books you will copy the letters and words

Notes to Remember:

- My letters sit on the line
- My lower-case letters are the same height as each other
- My upper-case letters touch the top of the line
- I start the letter at the right point
- I use finger spaces between each new letter or new word.

a a a

A A A

Aa Aa Aa

actual

address

appear

ENGLISH

- What is a preposition? - BBC Bitesize
- Watch the video on prepositions and then complete the tasks on the next slide in your books.

Y3

on	in honour of	inside	at	Due to
under	across	In summer	before	through

- In your books write down 'Missing Prepositions' as your title
- The sentences are all missing a preposition. Choose from the box below and complete each sentence so it makes sense.

1. "Dinner's ready!" said dad as he placed the pizza _____ the table.
2. Daniel always goes to breakfast club _____ school starts.
3. You have a doctor's appointment _____ 4 o'clock.
4. _____ the horrible weather, the BBQ was cancelled.
5. _____, we went on holiday to Greece.
6. Lucy hid _____ the wardrobe when they played hide and seek.
7. Ben finally found his missing toy; it was _____ his bed the whole time.
8. They held a party _____ the Queen's Jubilee.
9. Courtney had to squeeze _____ the crowd of people to get to her friends.
10. Micheala, my best friend, lives in a house _____ the road from mine.

Y4

- Title: Prepositions for Location
- Look at each of the images. By each image there is a question.
- Write a sentence with a preposition and circle or underline your preposition.
- Look at the example I gave.

Example:

Where is the mouse?

The mouse is sitting happily on the biscuit jar.

Your turn:

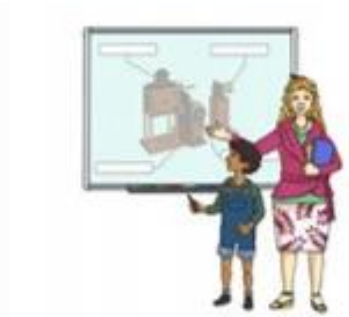

Where is the pupil standing?

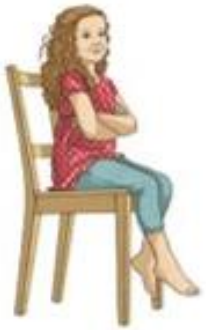

Where is the girl sitting?

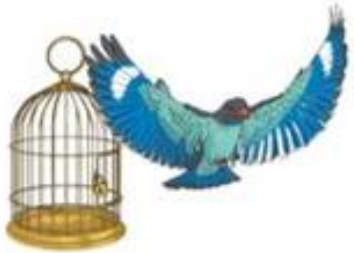

Where did the bird fly?

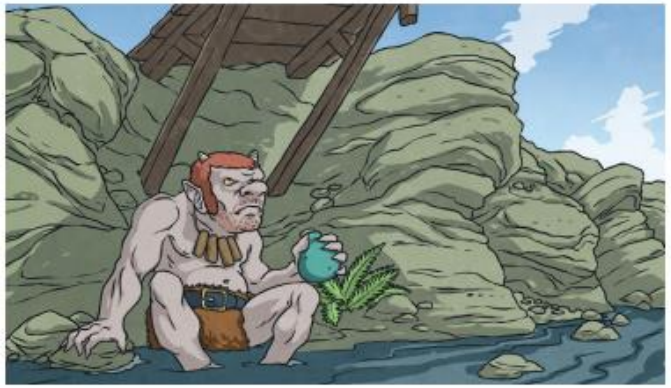

Where is the troll?

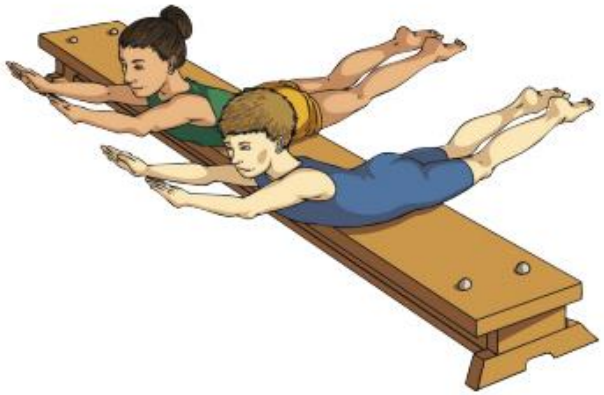

What are the children doing?

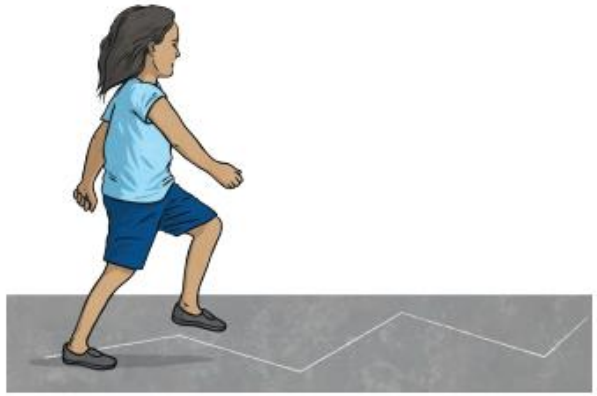

Where is the girl marching?