# YEAR 1 MATHS HOMEWORK

# Sort 2-D shapes

**1** Match the groups of shapes to the labels.

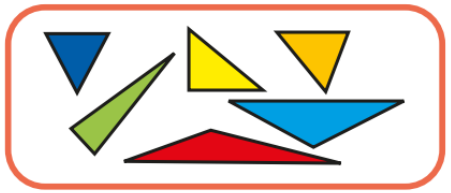

rectangles

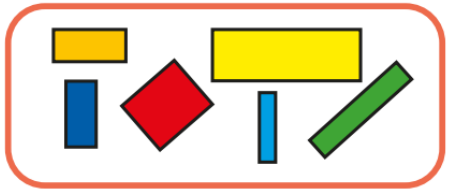

circles

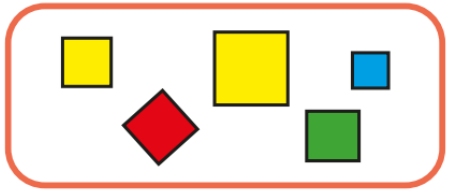

triangles

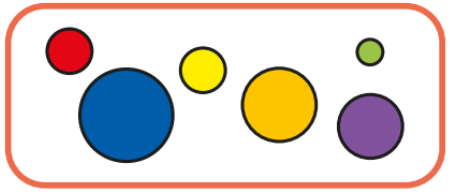

squares

**2**

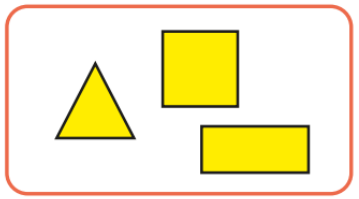

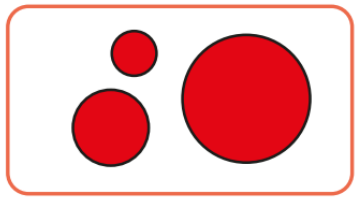

How have the shapes been sorted?

**3**

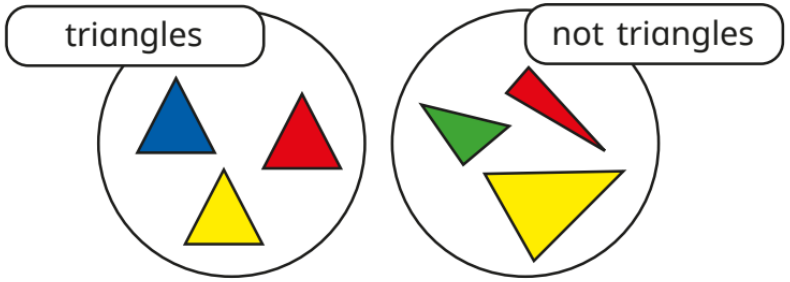

Max has sorted some shapes.

**a)** Is Max correct?

**b)** Draw a shape that is not a triangle.

**4**

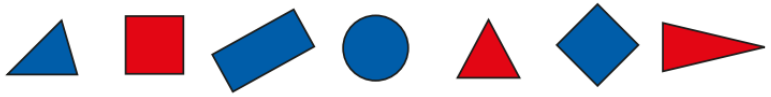

Sort the shapes into two groups.

A B C D E F G

Compare answers as a class.